COMPLETA IL CRUCINUMERI

maestralu.altervista.org

											+			
									7	+	6	=		
											=			

COMPLETA LE RUOTE DELLE ADDIZIONI

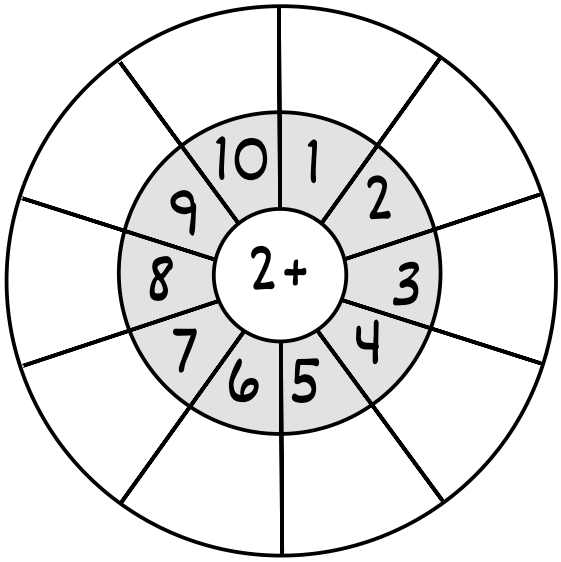

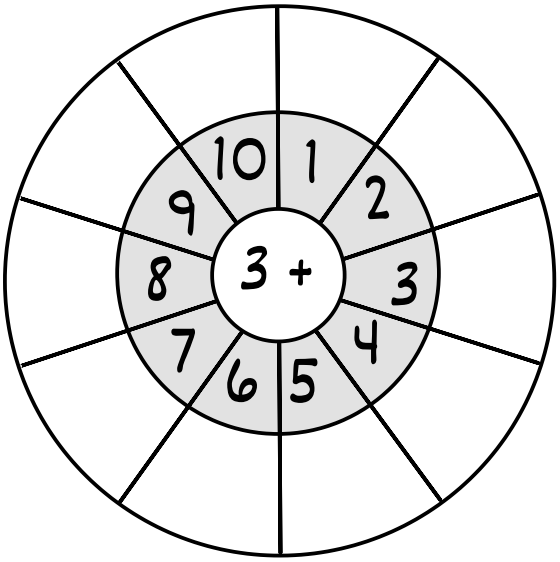

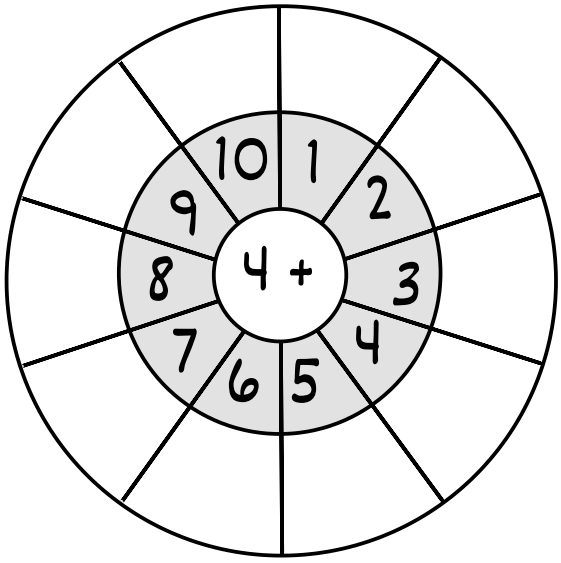

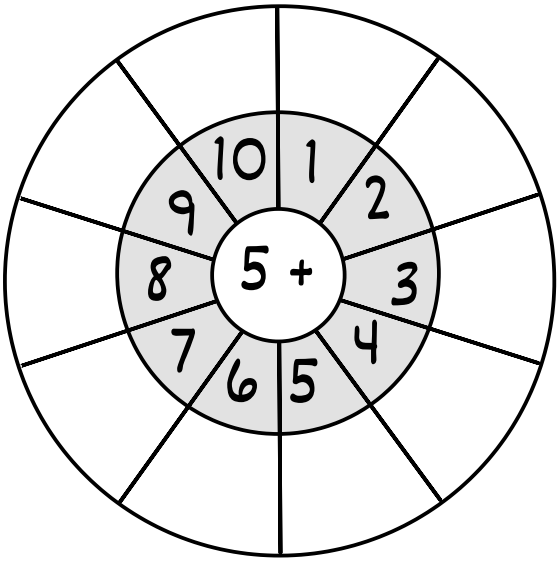

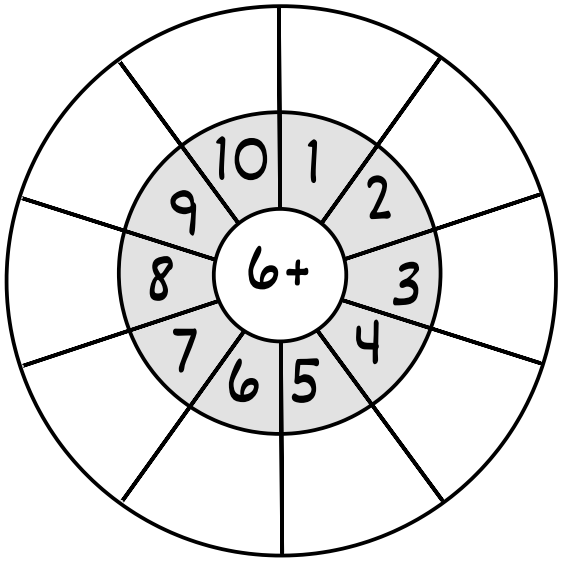

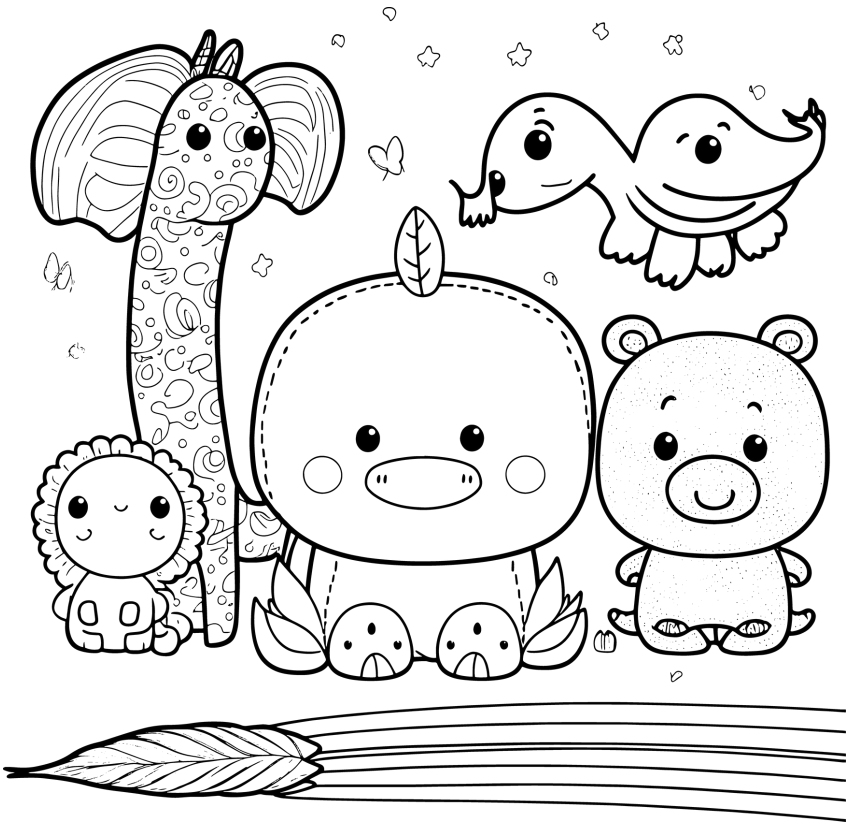

maestralu.altervista.org

COMPLETA LE RUOTE DELLE ADDIZIONI

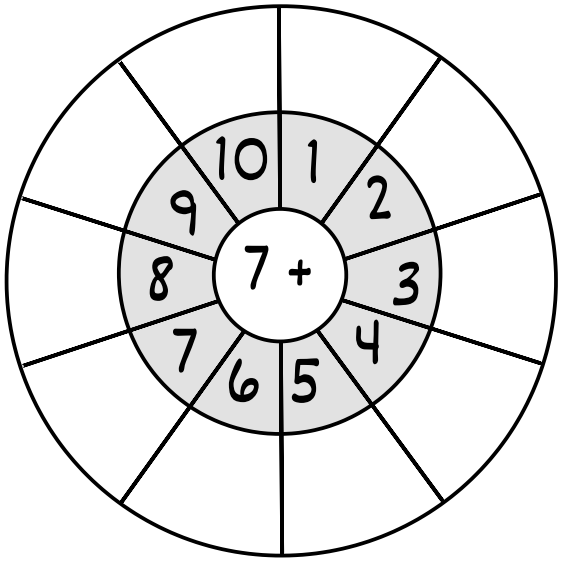

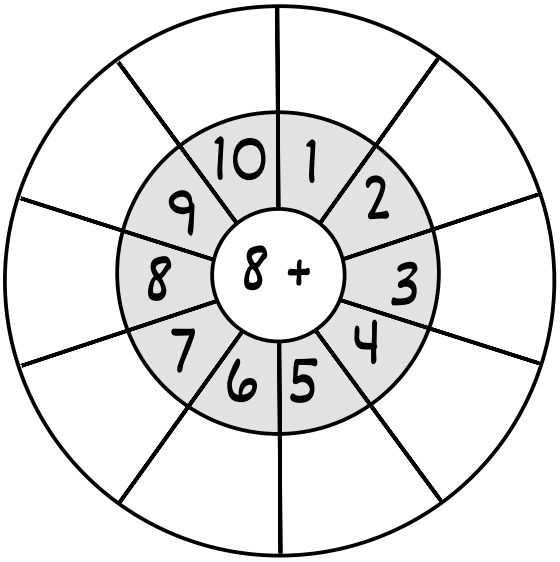

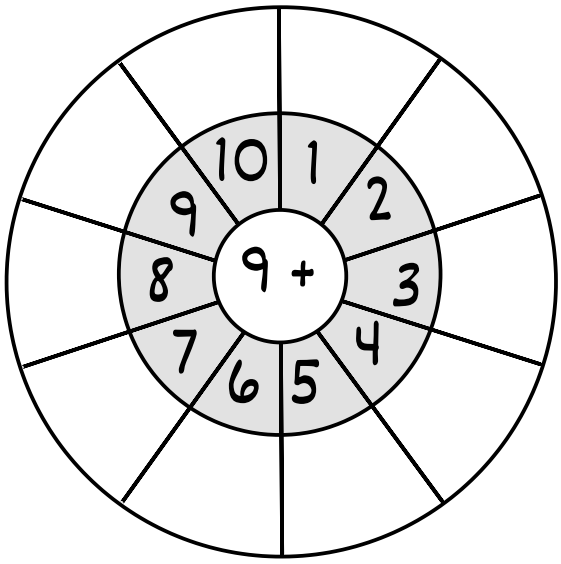

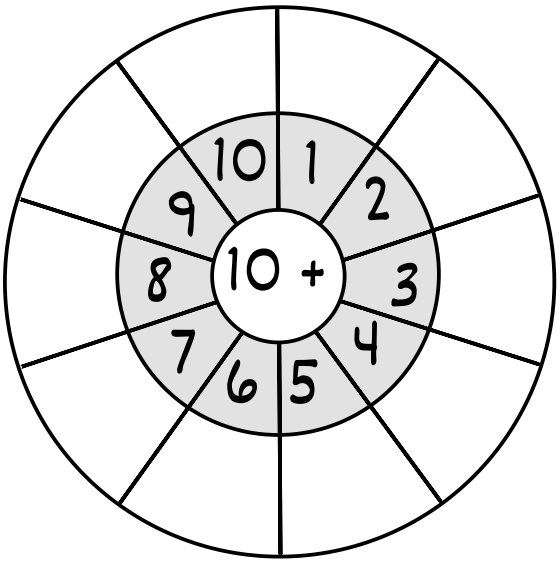

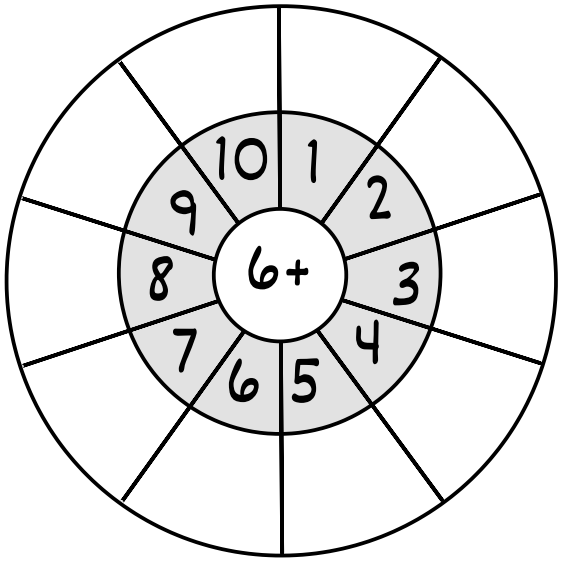

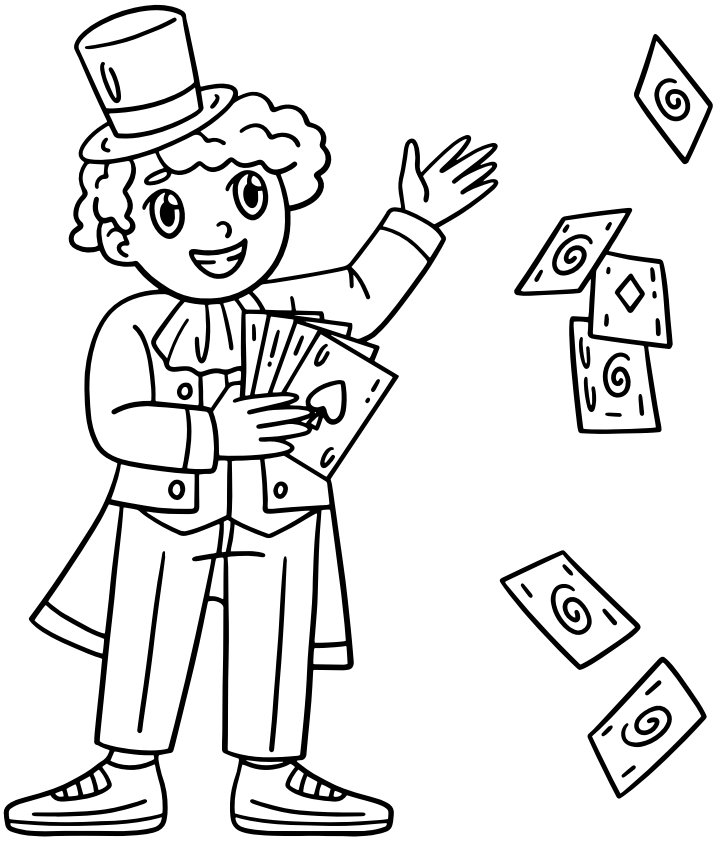

maestralu.altervista.org

COMPLETA LE RUOTE DELLE ADDIZIONI

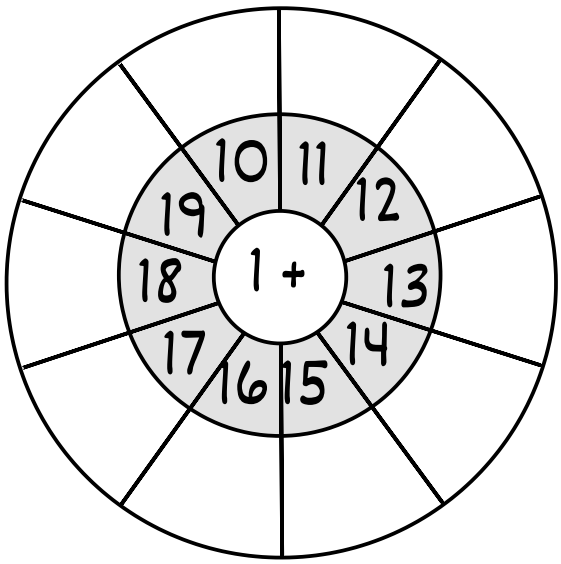

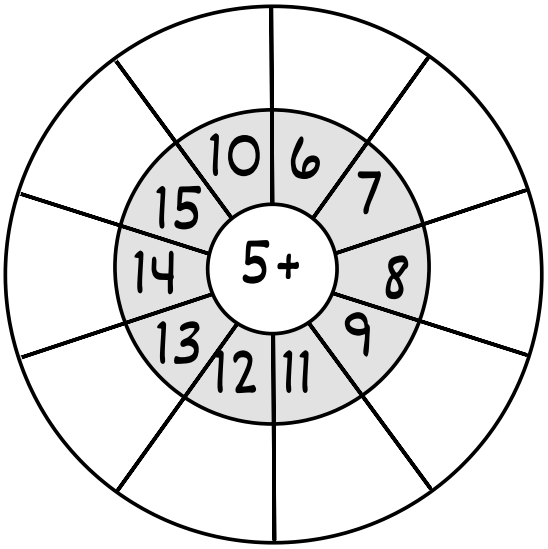

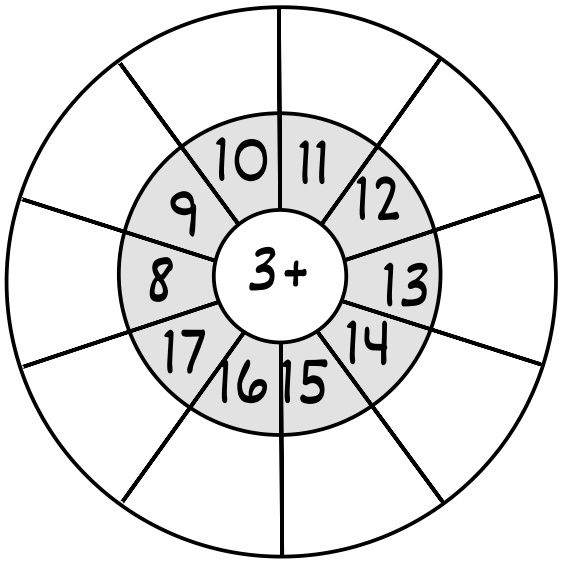

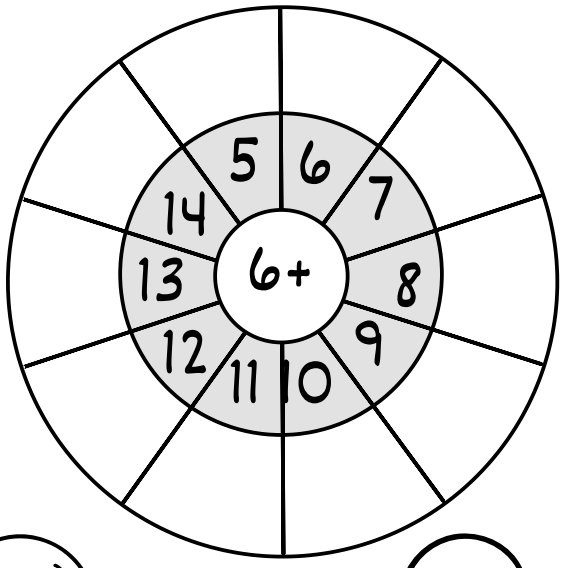

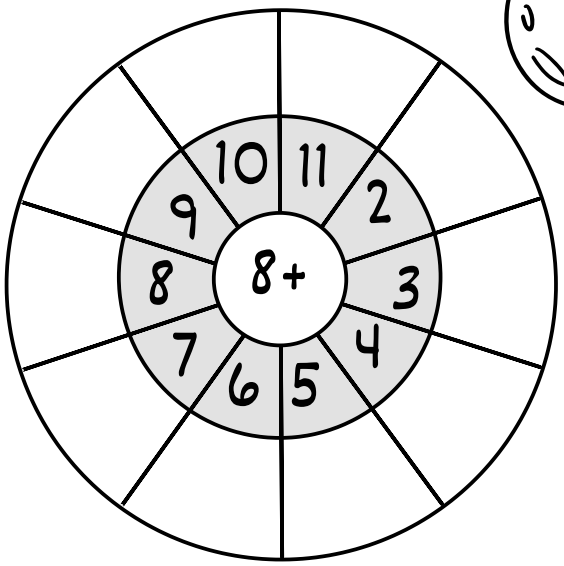

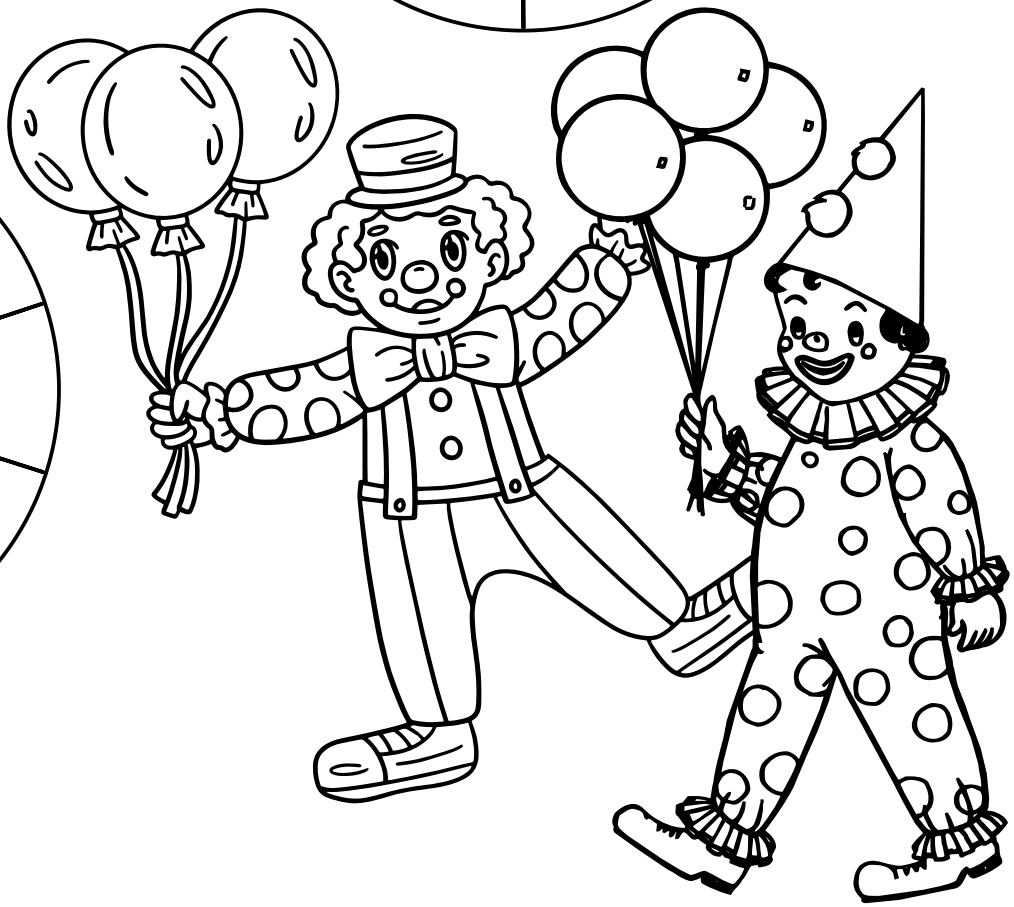

maestralu.altervista.org

COLORA OGNI POPIT COME INDICATO

maestralu.altervista.org

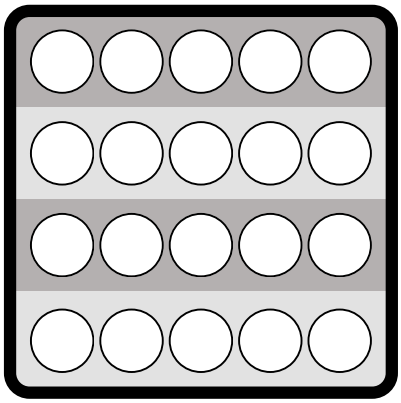

13 + 2 =

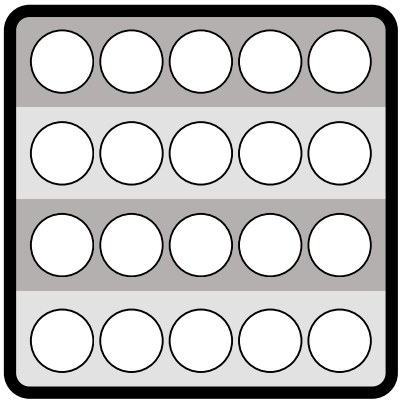

12 + 6 =

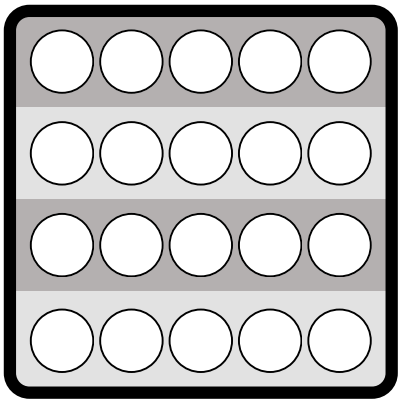

9 + 6 =

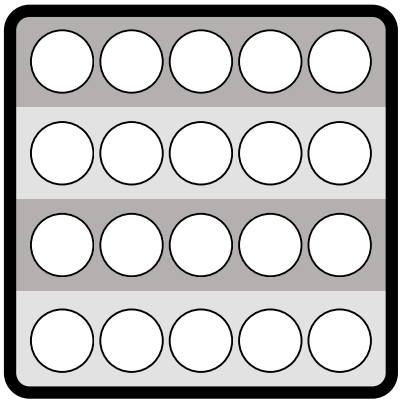

14 + 4 =

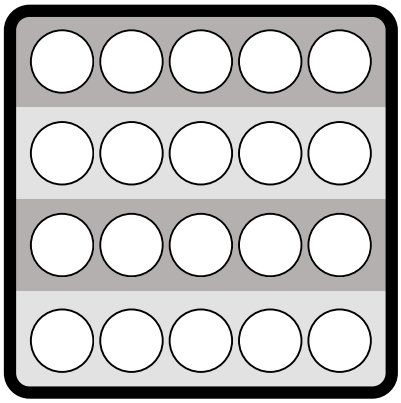

7 + 9=

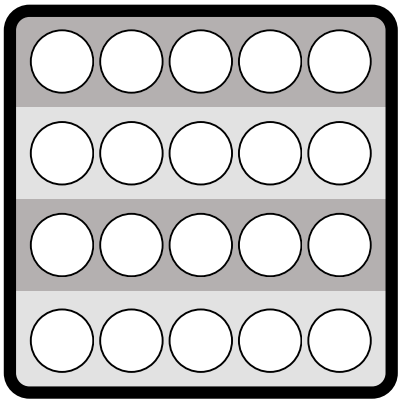

8 + 6 =

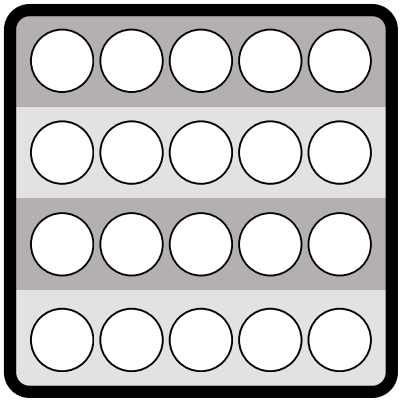

11 + 8 =

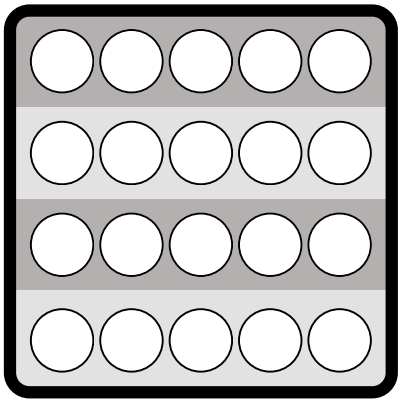

9 + 9 =

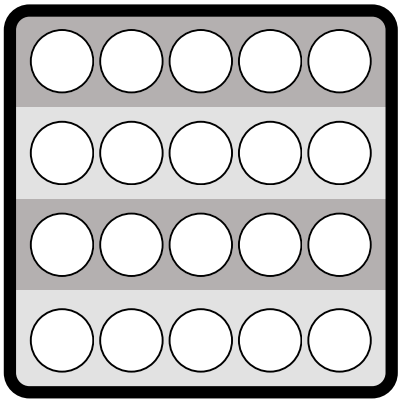

15 + 3 =

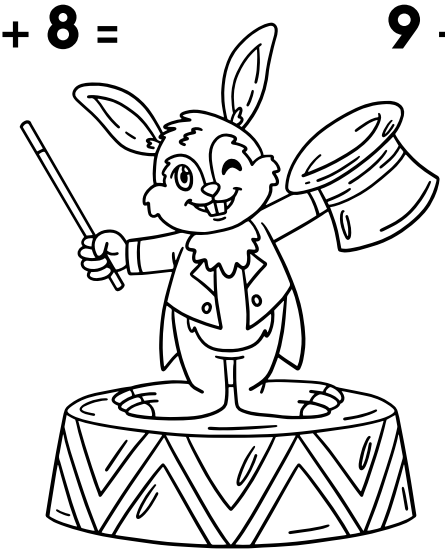

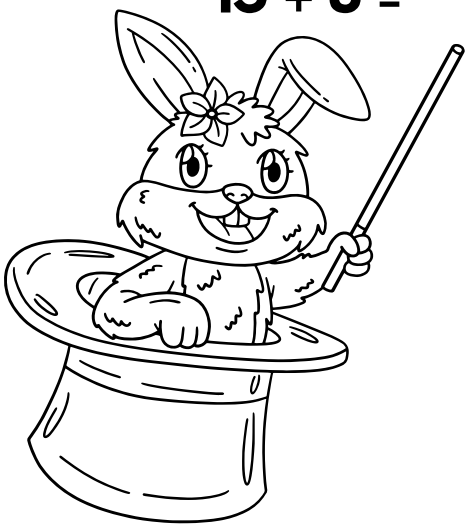

maestralu.altervista.org

ESEGUI LA CATENA DI ADDIZIONI

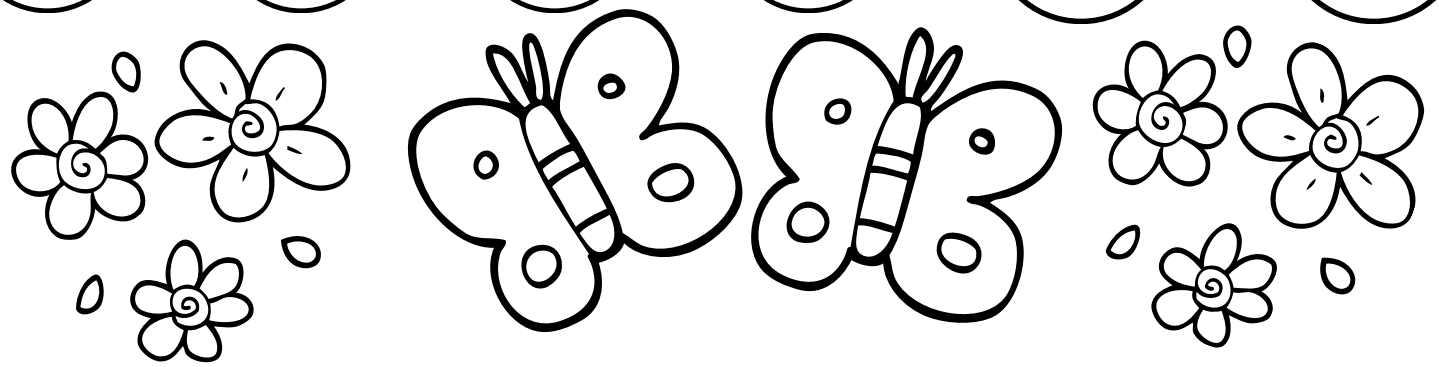

+2 +2 +4 +3 +1

6 ○ ○ ○ ○ ○ ○

+2 +3 +1 +5 +5

4 ○ ○ ○ ○ ○ ○

+3 +3 +2 +1 +4

7 ○ ○ ○ ○ ○ ○

+2 +3 +2 +4 +3

3 ○ ○ ○ ○ ○ ○

+7 +2 +2 +4 +1

2 ○ ○ ○ ○ ○ ○

maestralu.altervista.org

ESEGUI LA CATENA DI CALCOLI.

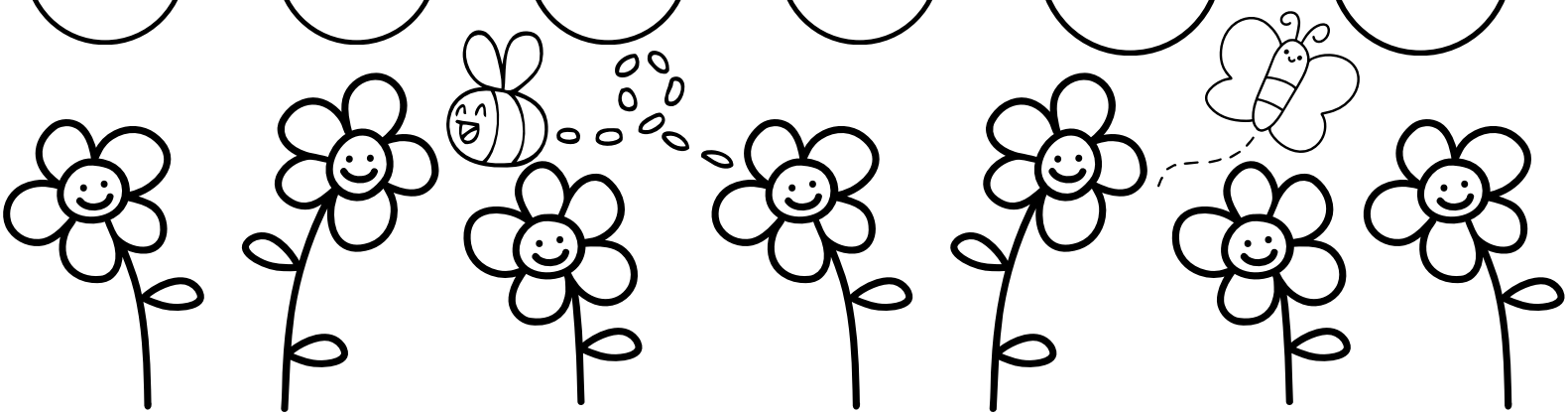

+4 +8 - 2 - 3 - 4

6

+4 +2 +5 -10 - 4

9

+10 +3 -6 -4 +8

3

+4 +3 +1 -5 +3

5

+6 +2 -7 + 5 +3

4

maestralu.altervista.org

ESEGUI I CALCOLI IN RIGA

12 + 5 =	11 + 4 =	13 + 2 =
13 + 3 =	15 + 6 =	16 + 3 =
11 + 9 =	14 + 5 =	10 + 9 =
3 + 11 =	13 + 6 =	9 + 4 =
13 + 5 =	3 + 16 =	2 + 9 =
7 + 12 =	5 + 10 =	13 + 6 =

SCRIVI L'OPERAZIONE RAPPRESENTATA CON I BAM

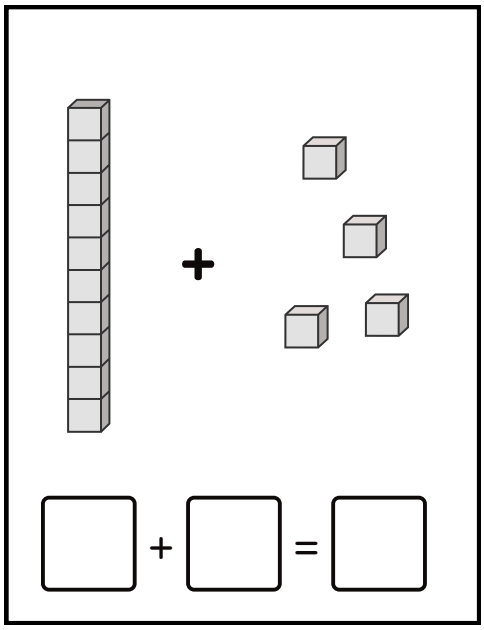

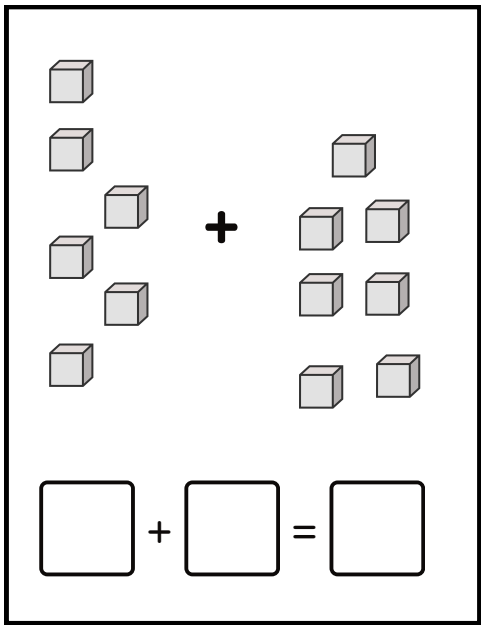

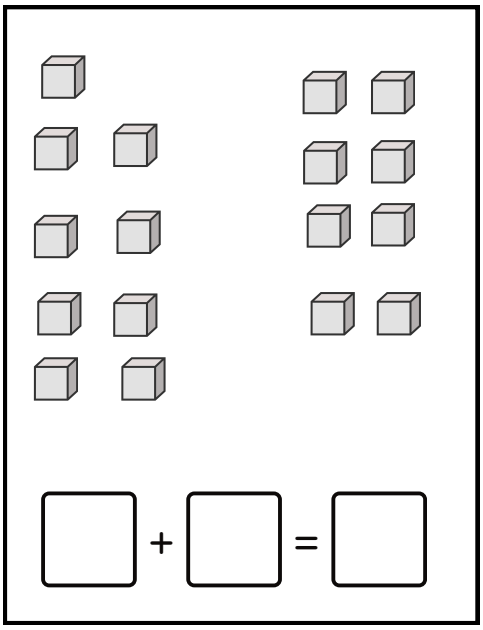

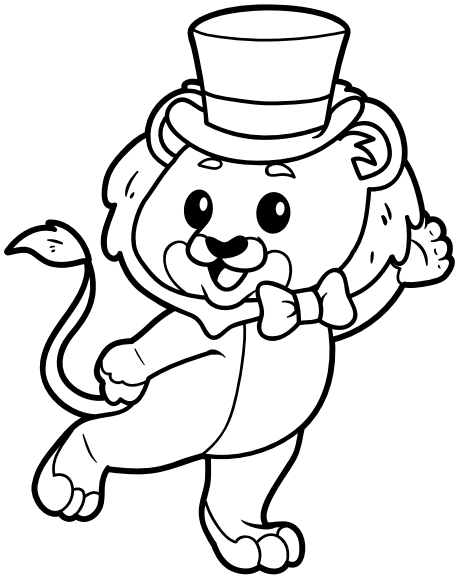

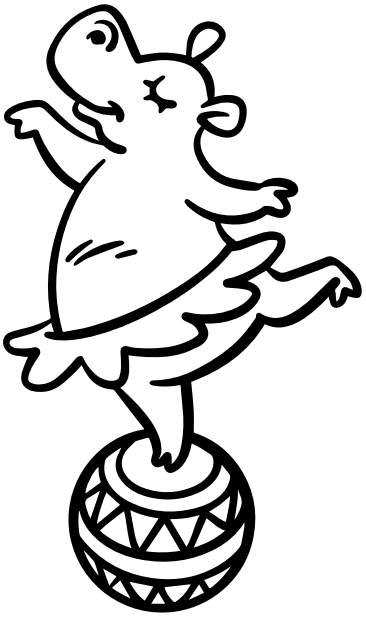

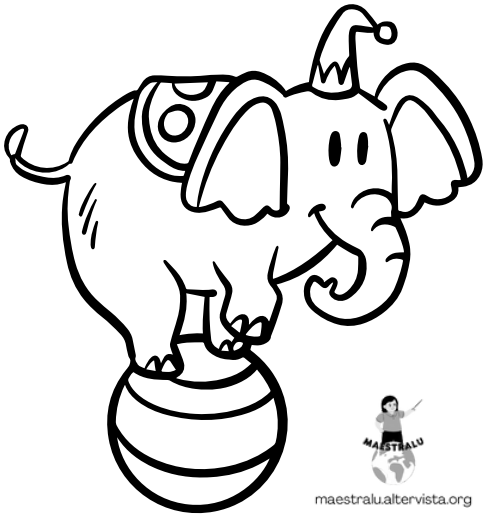

maestralu.altervista.org

maestralu.altervista.org

SCRIVI L'OPERAZIONE CORRISPONDENTE ALLA SITUAZIONE.

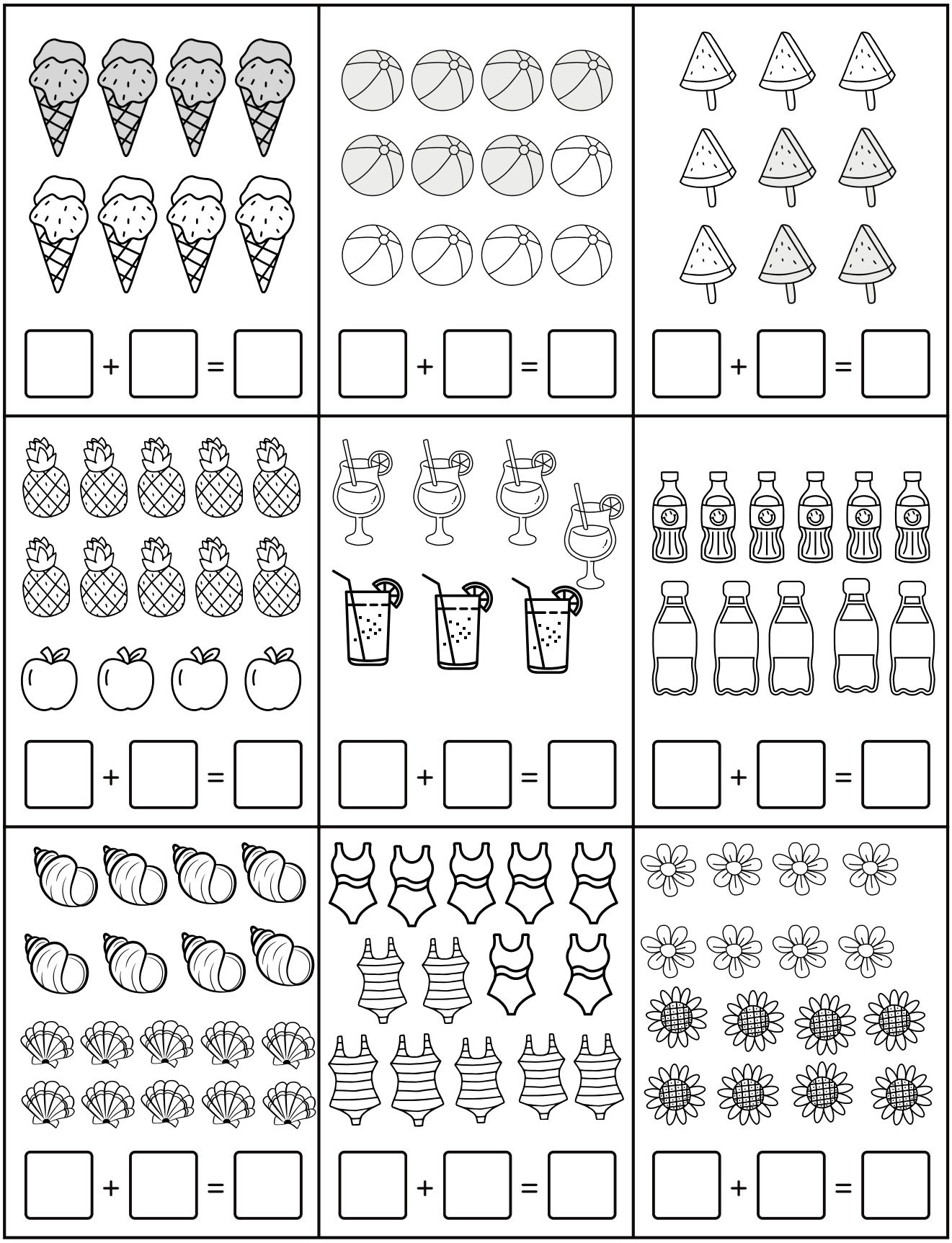

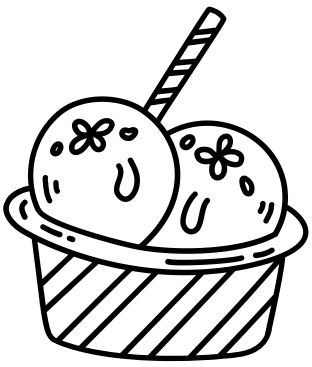

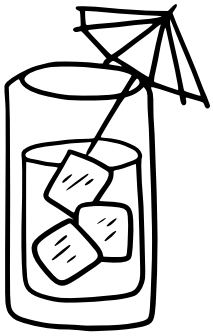

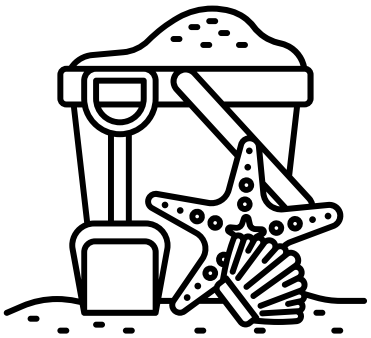

maestralu.altervista.org

ESEGUI LE ADDIZIONI SULLA LINEA DEI NUMERI.

2 + 3 = 5

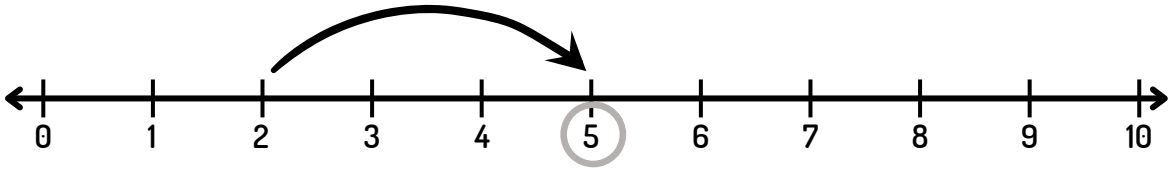

4 + 5 = ☐

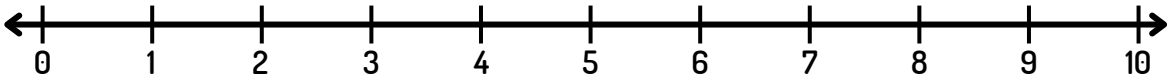

3 + 3 = 0

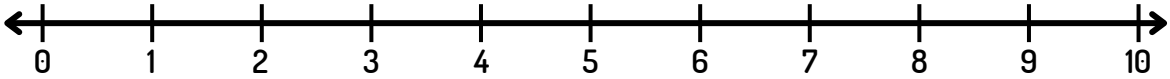

6 + 2 = ☐

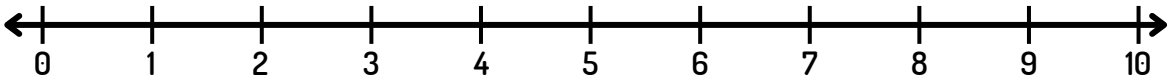

3 + 5 = ☐

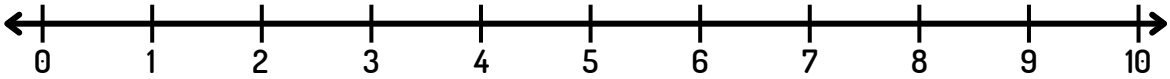

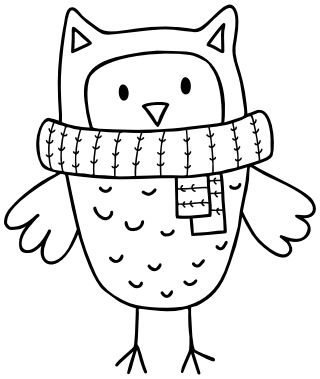

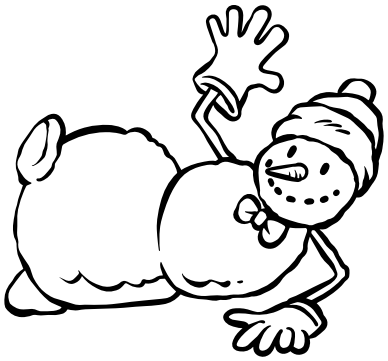

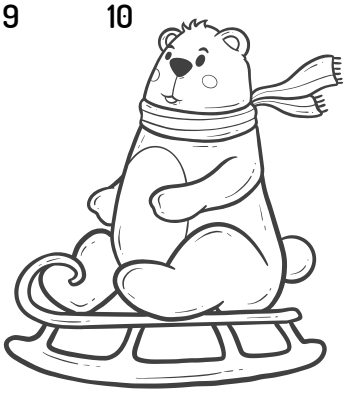

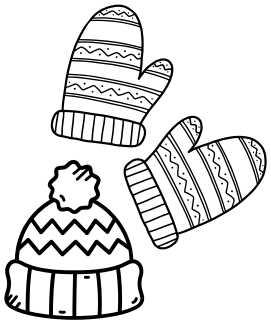

ESEGUI LE ADDIZIONI SULLA LINEA DEI NUMERI.

maestralu.altervista.org

3 + 2 + 2 = 7

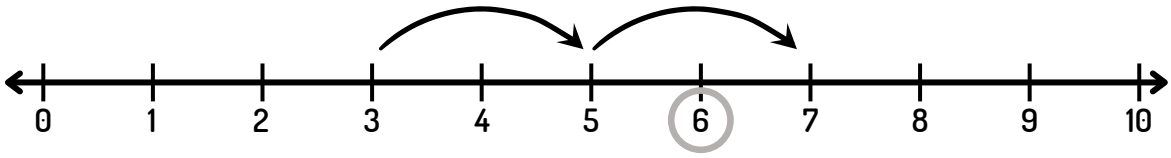

4 + 1 + 4 =

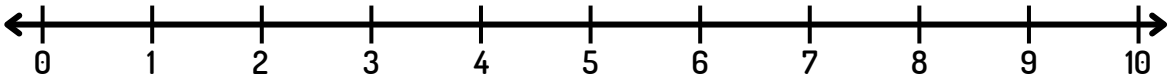

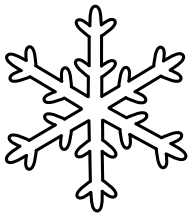

1 + 3 + 4 =

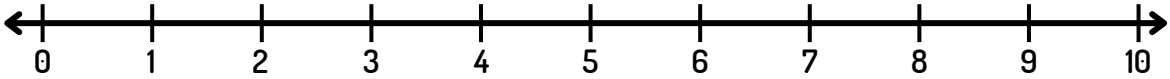

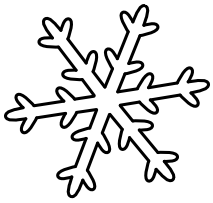

3 + 3 + 2 =

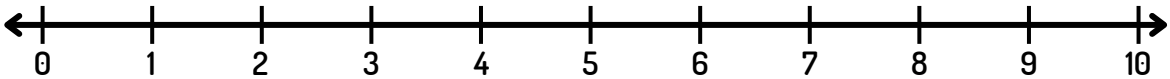

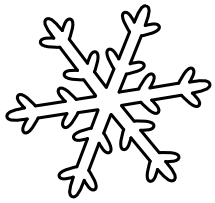

5 + 2 + 3 =

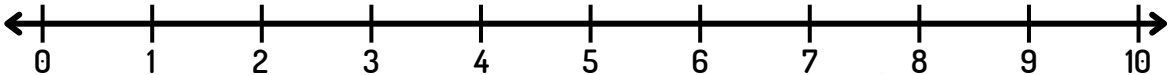

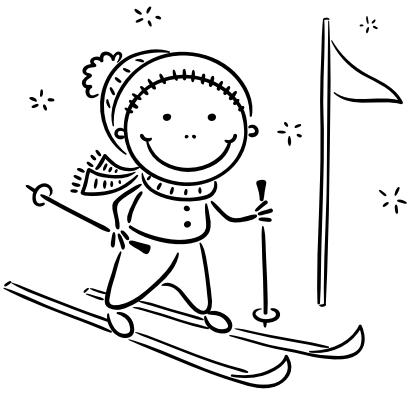

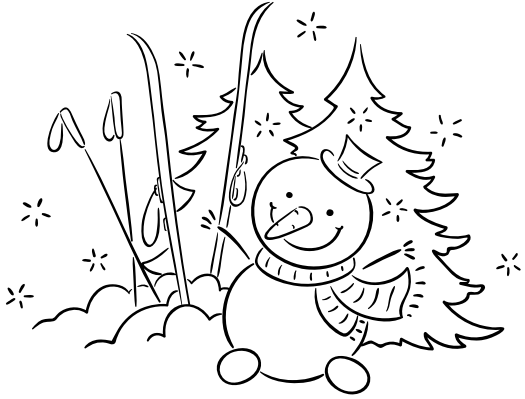

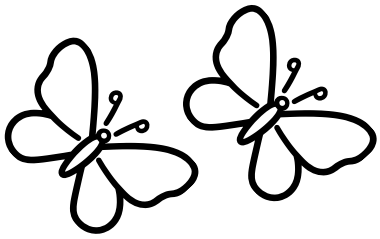

Esegui le addizioni sulla linea dei numeri.

maestralu.altervista.org

3 + 8 + 6= 17

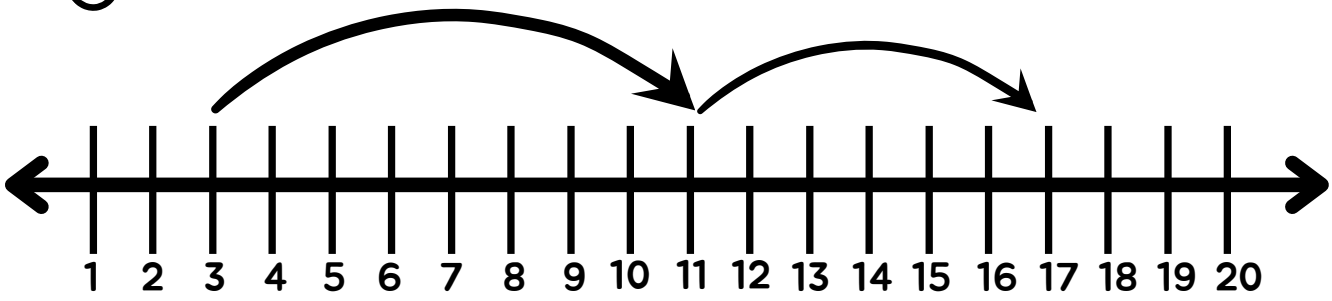

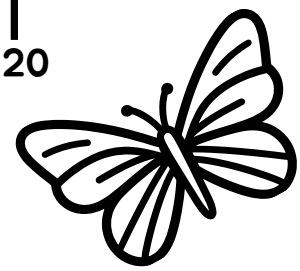

4 + 5 + 4 = ☐

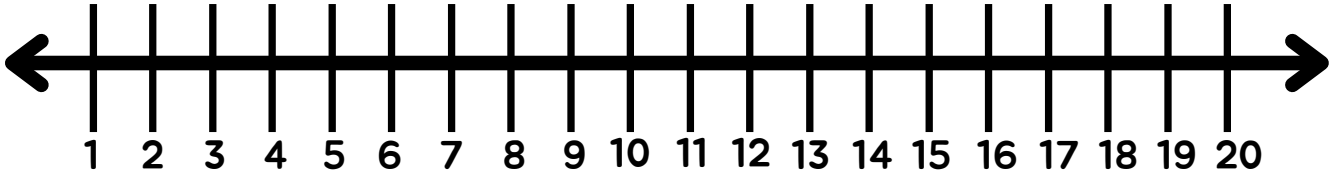

6 + 2 + 4 = ☐

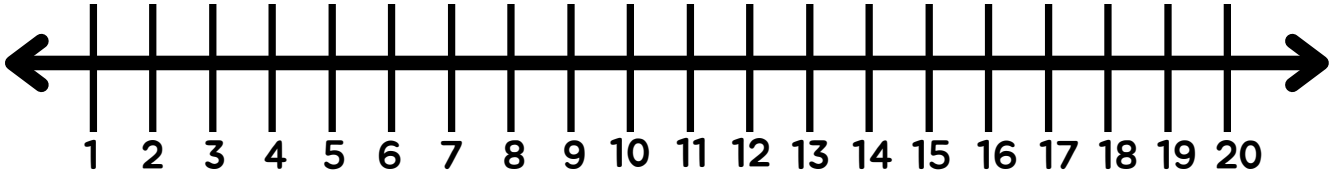

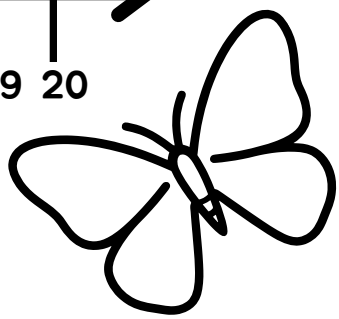

4 + 4 +5 ☐

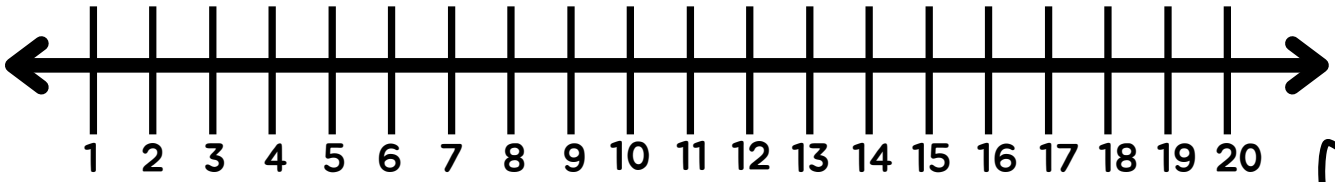

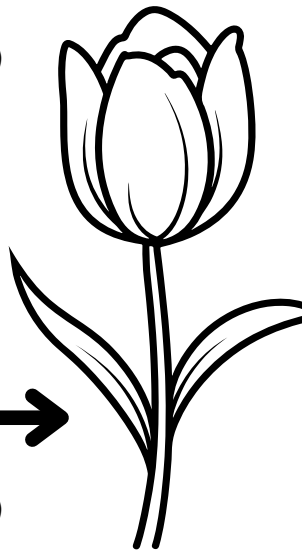

3 + 7 + 6 = ☐

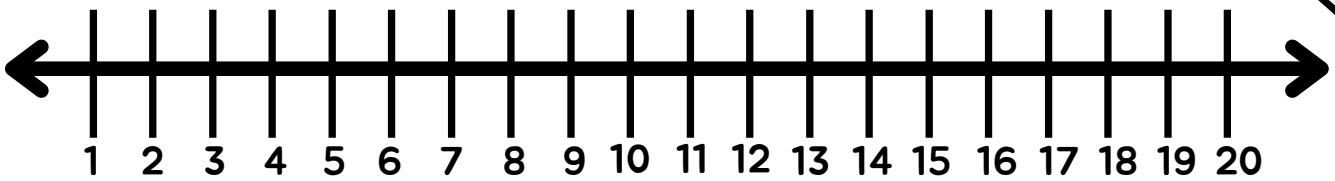

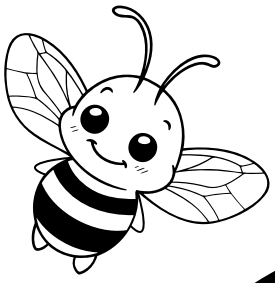

ESEGUI LE ADDIZIONI SULLA LINEA DEI NUMERI.

maestralu.altervista.org

3 + 9 = 12

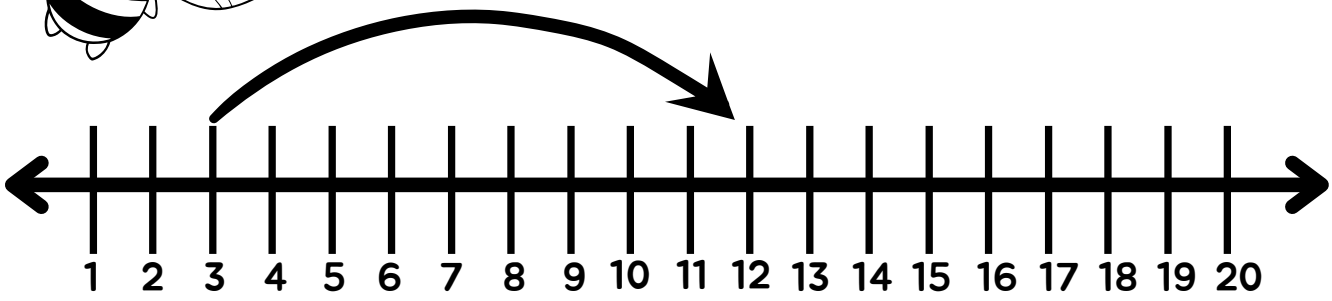

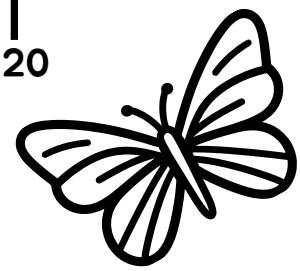

7 + 5 = ☐

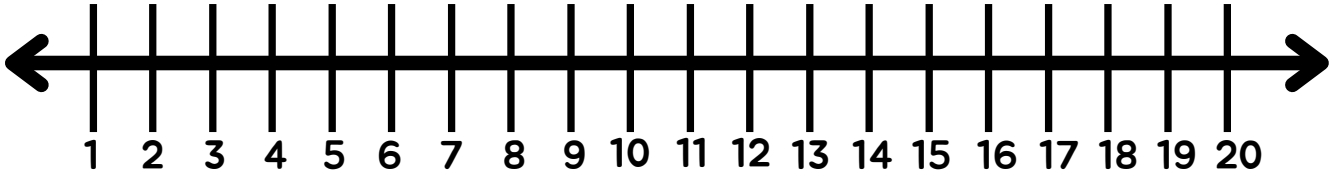

8 + 7 = ☐

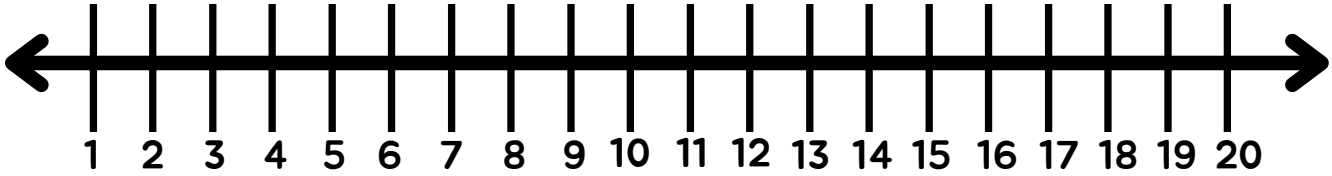

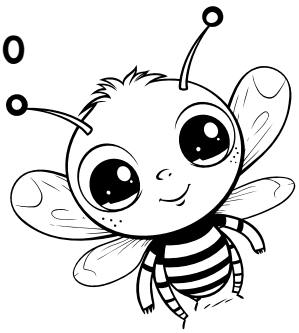

6 + 8 = ☐

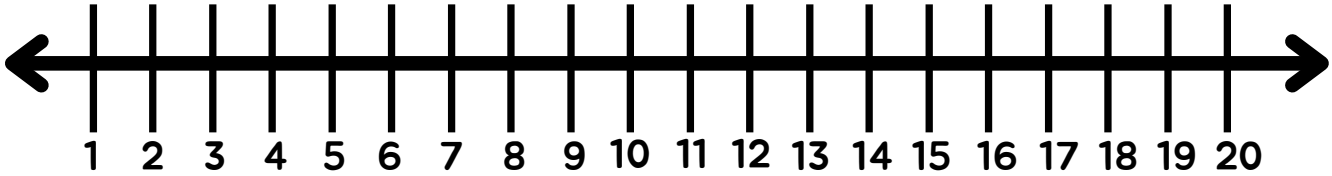

4 + 9 = ☐

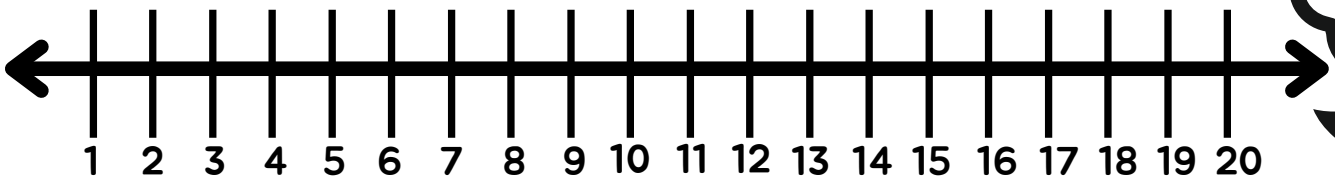

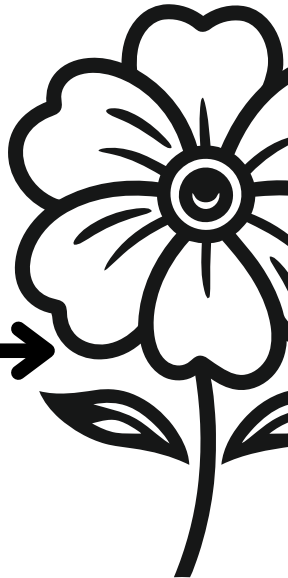

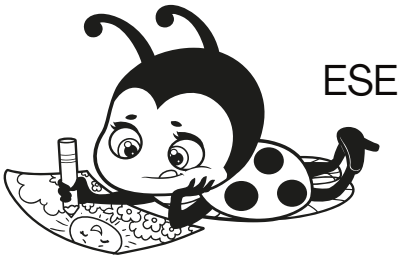

ESEGUI LE ADDIZIONI SULLA LINEA DEI NUMERI.

maestralu.altervista.org

12 + 5 = 17

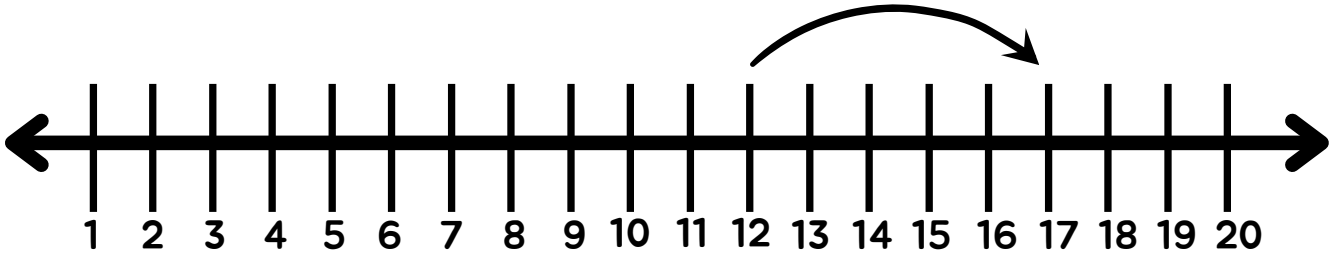

14 + 6 = ☐

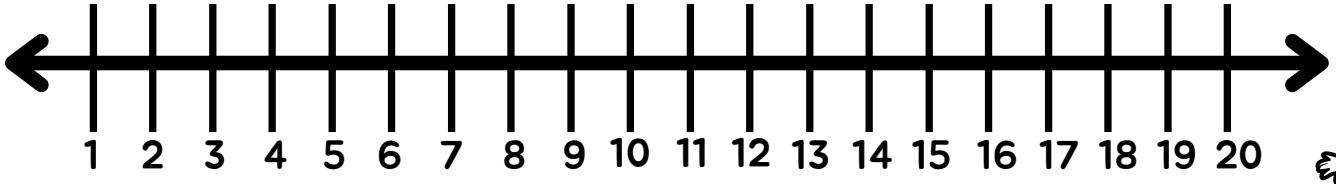

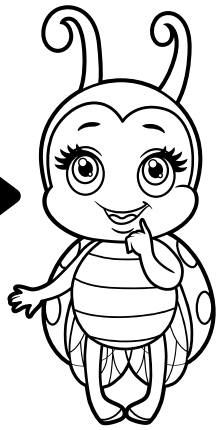

11 + 5 = ☐

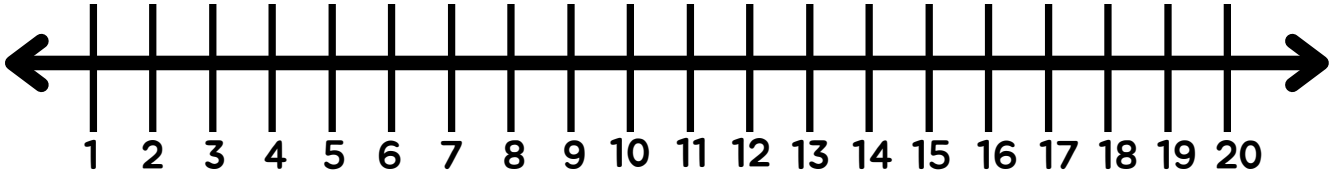

12 + 8 = ☐

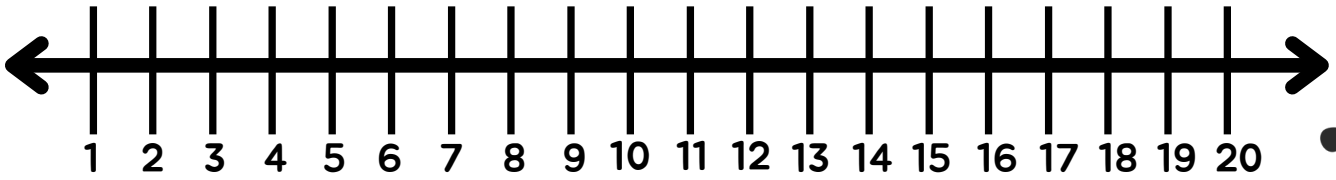

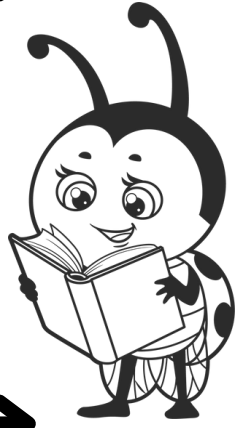

15 + 4= ☐

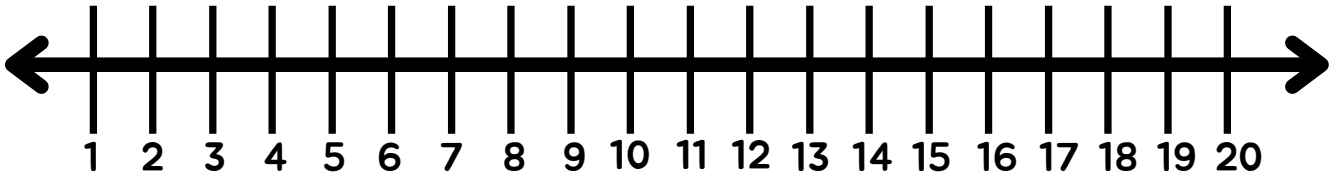

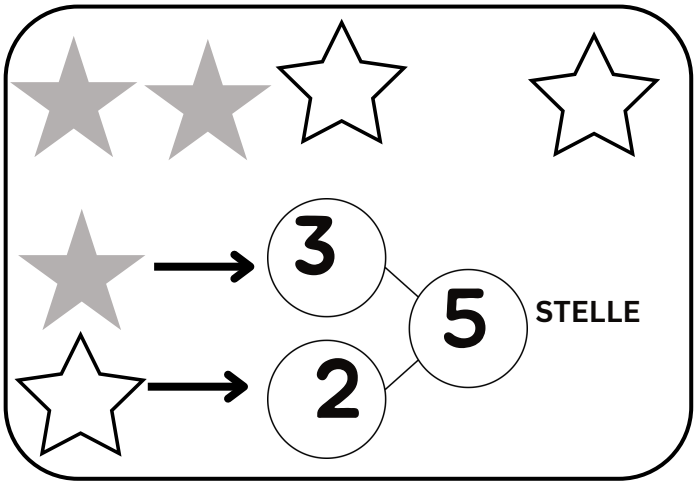

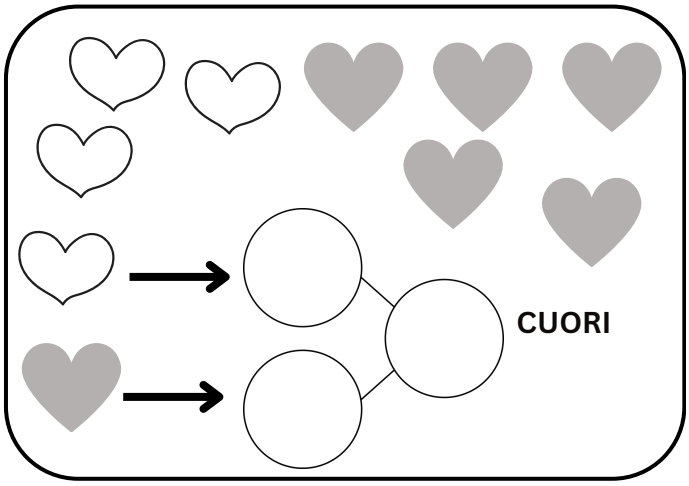

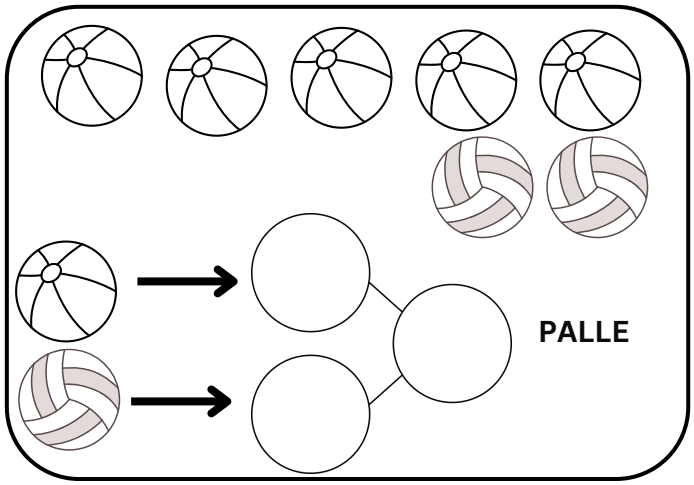

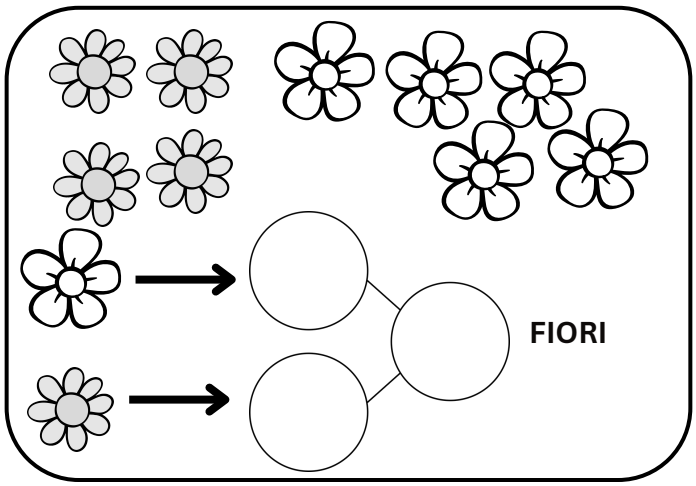

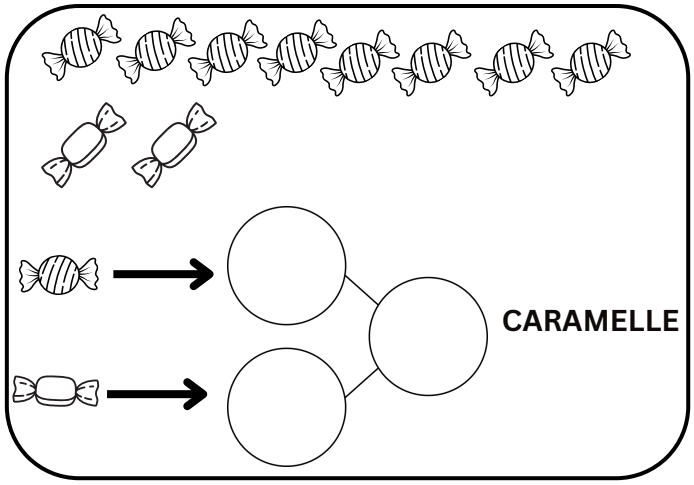

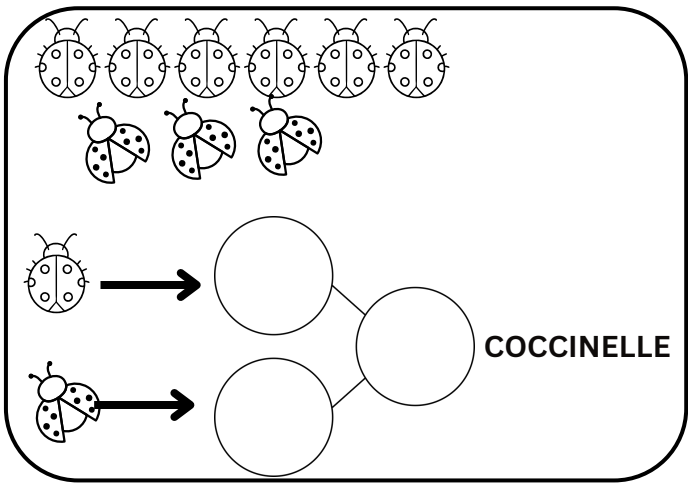

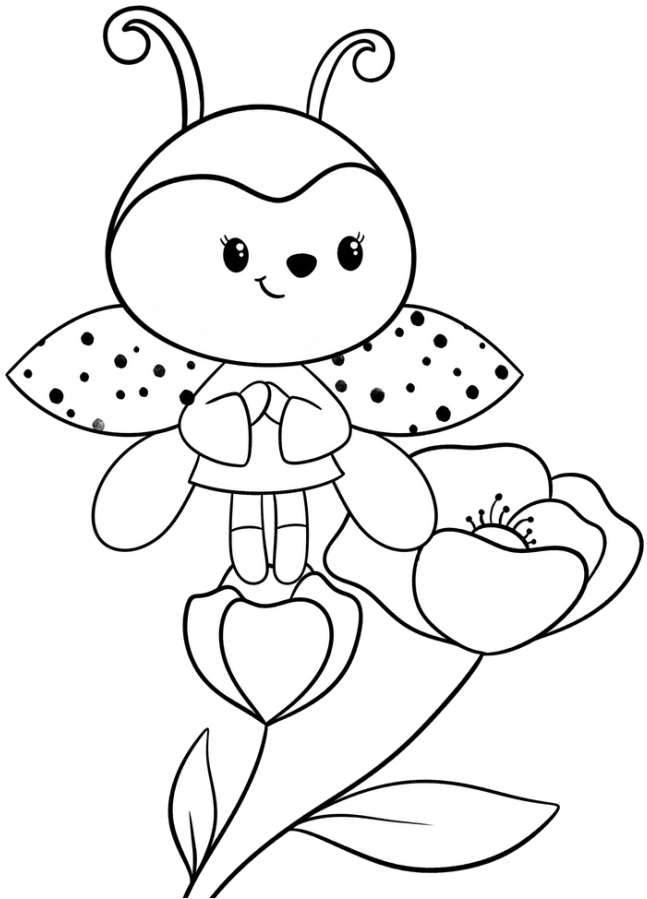

OSSERVA E COMPLETA CON I NUMERI. SEGUI L'ESEMPIO.

maestralu.altervista.org

ESEGUI LE ADDIZIONI. SEGUI L'ESEMPIO.

maestralu.altervista.org

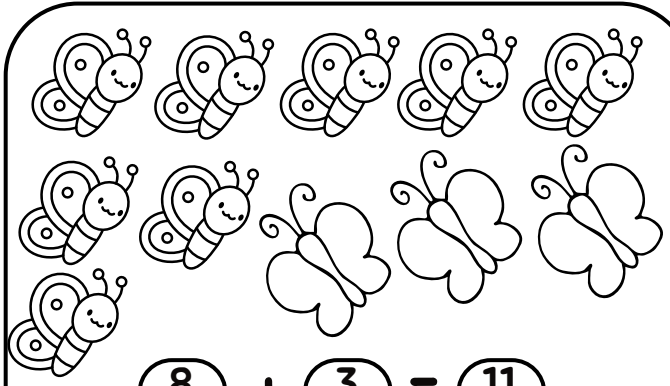

8 + 3 = 11

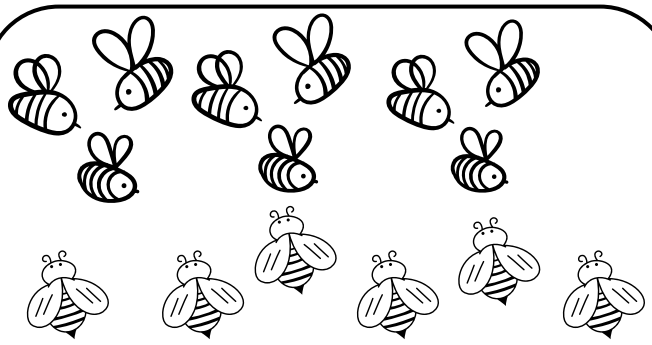

9 + 6 = ◯

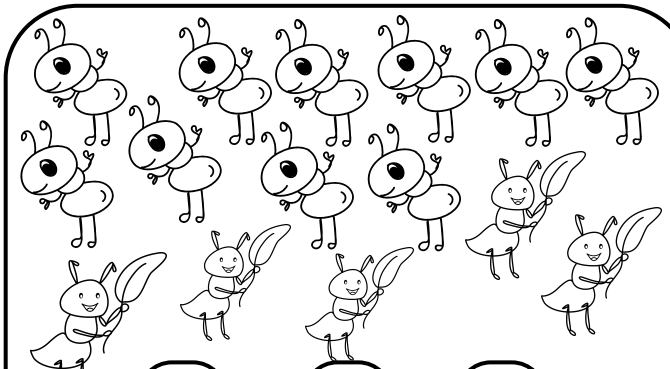

10 + 5 = ◯

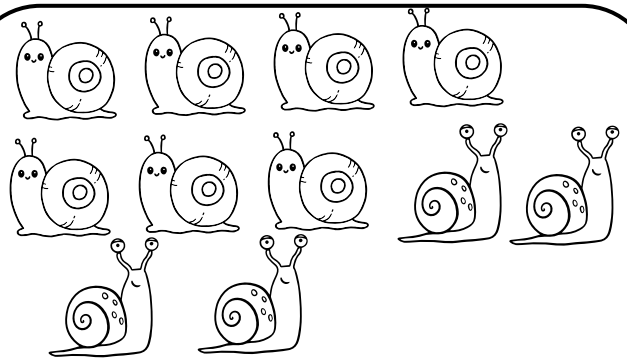

7 + 4 = ◯

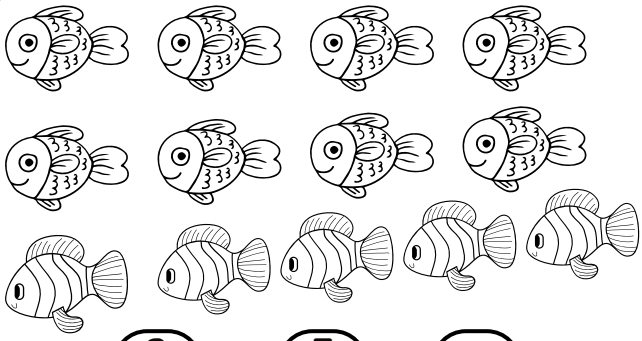

8 + 5 = ◯

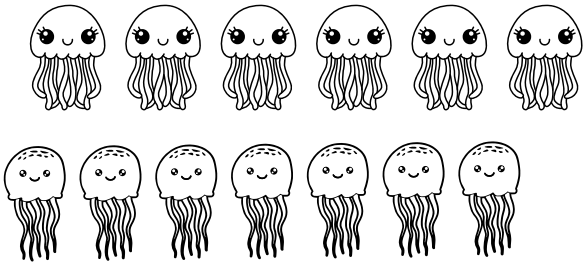

6 + 7 = ◯

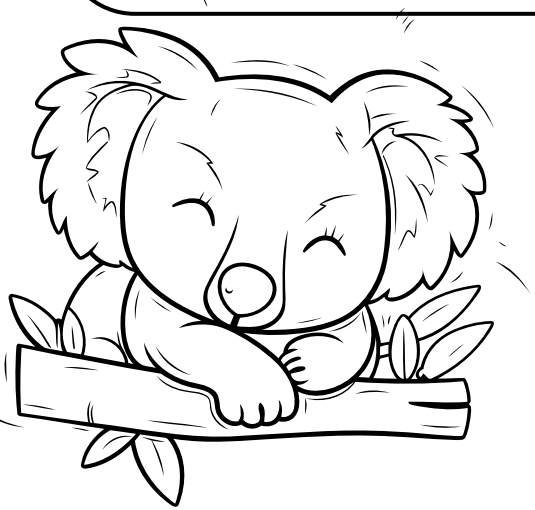

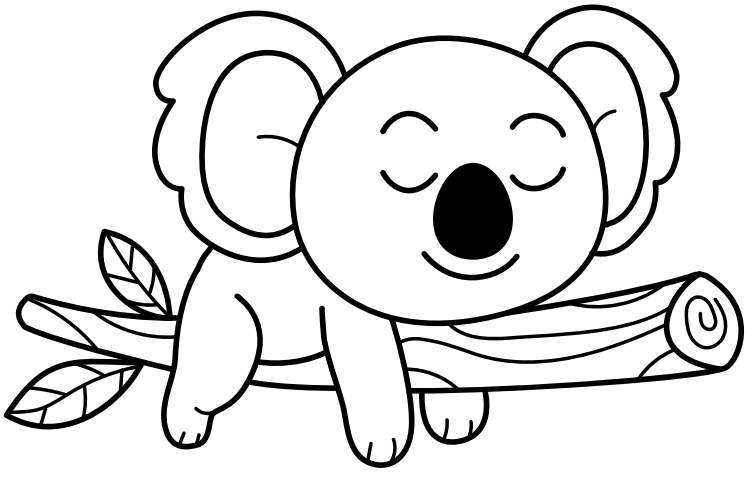

AGGIUNGI GLI ELEMENTI MANCANTI ED ESEGUI LE ADDIZIONI.

maestralu.altervista.org

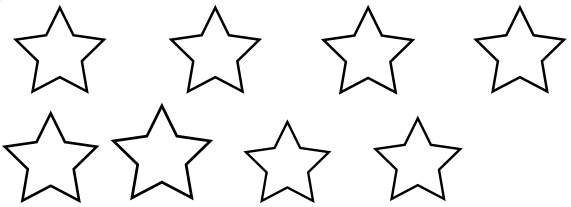

8 + 2 = 5

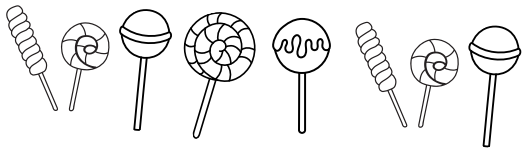

8 + 4 = ◯

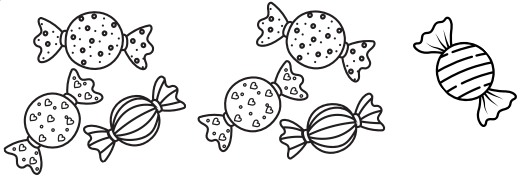

7 + 8 = ◯

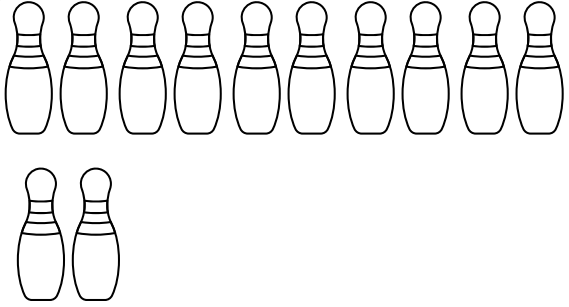

12 + 6 = ◯

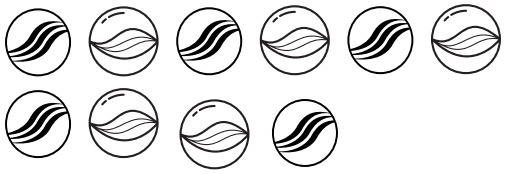

9 + 9 = ◯

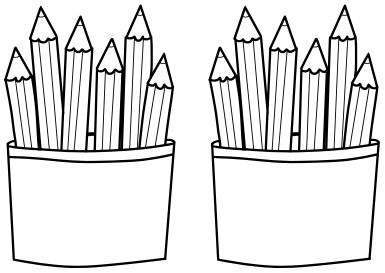

12 + 7 = ◯

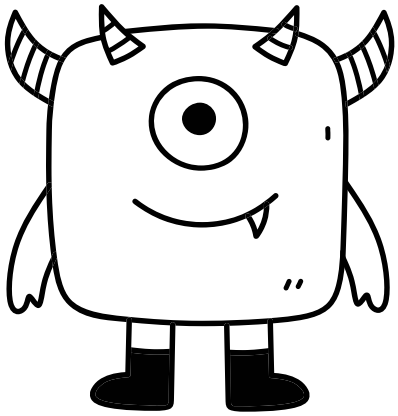

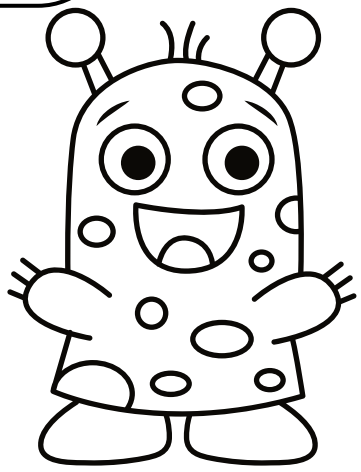

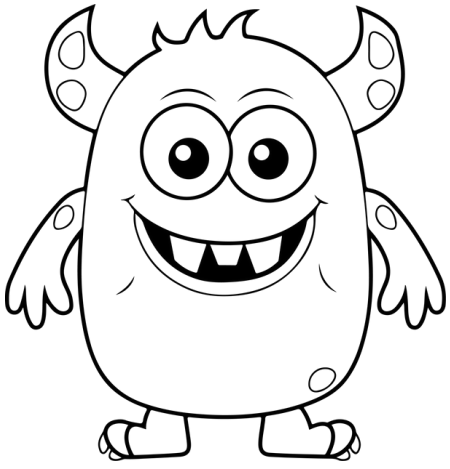

maestralu.altervista.org

SCRIVI L'OPERAZIONE CORRISPONDENTE ALLA SITUAZIONE.

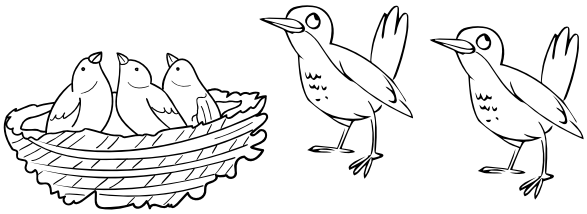

3 + 2 = 5

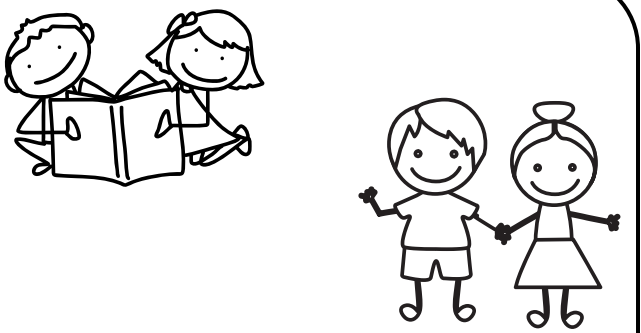

◯ + ◯ = ◯

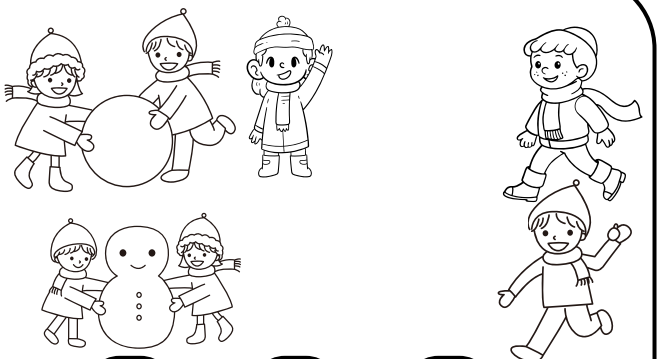

◯ + ◯ = ◯

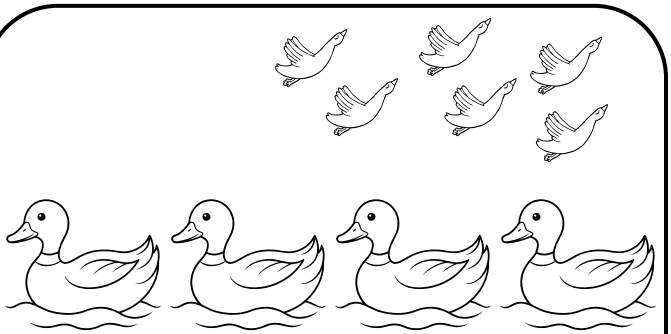

◯ + ◯ = ◯

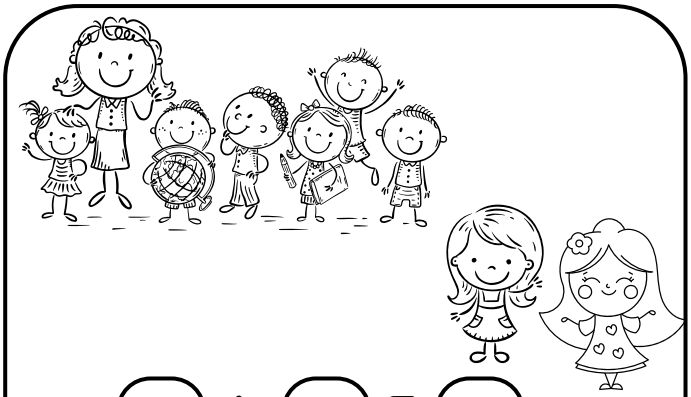

◯ + ◯ = ◯

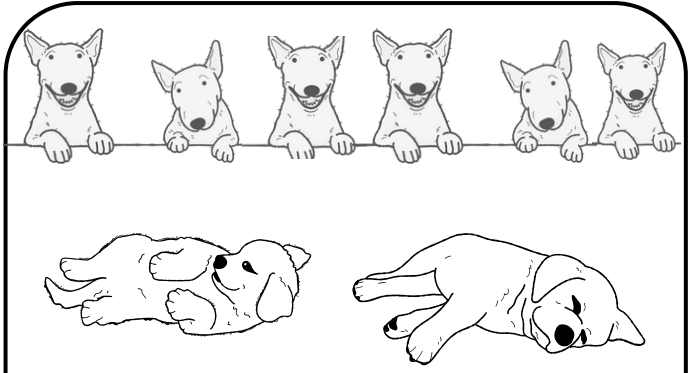

◯ + ◯ = ◯

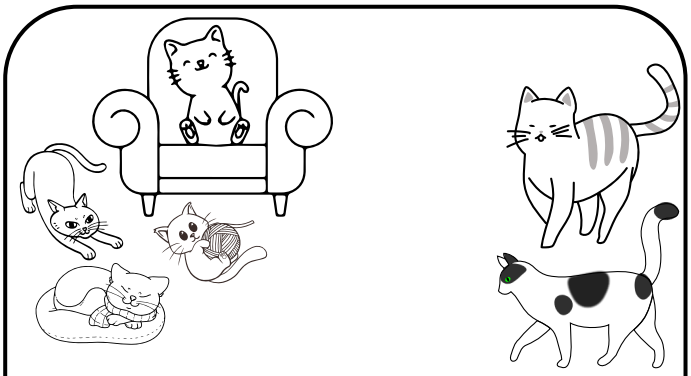

◯ + ◯ = ◯

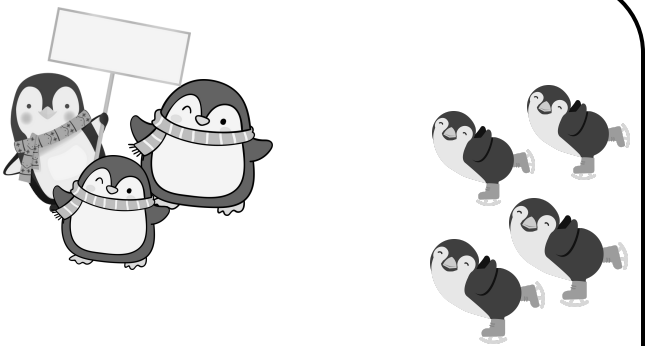

◯ + ◯ = ◯

ADDIZIONI CON LE MANI

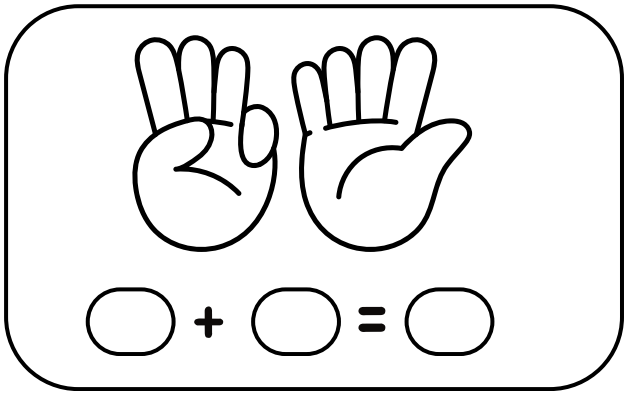

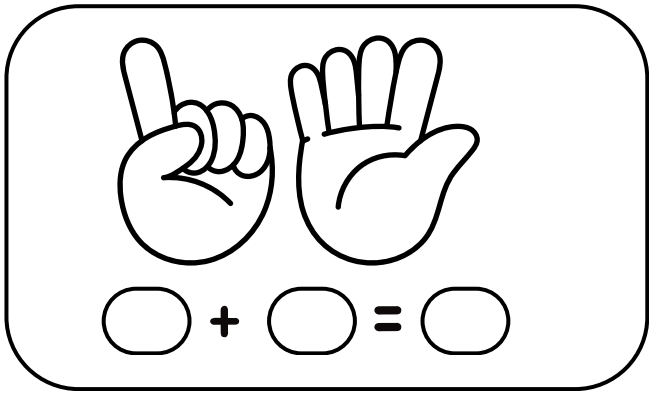

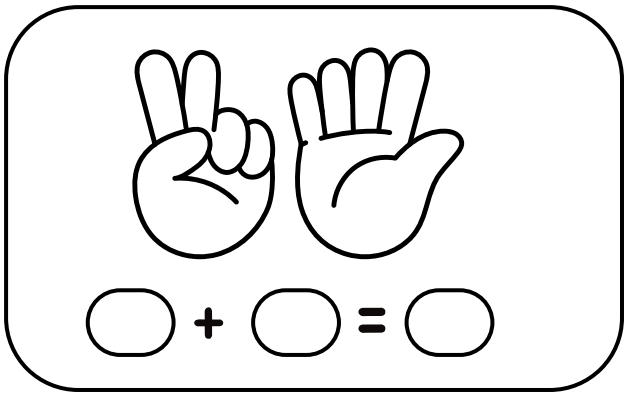

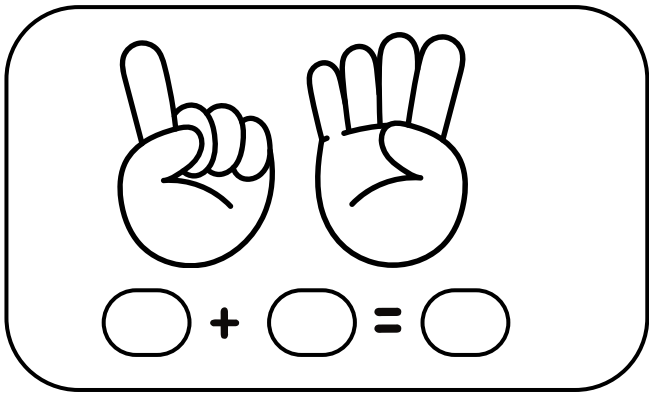

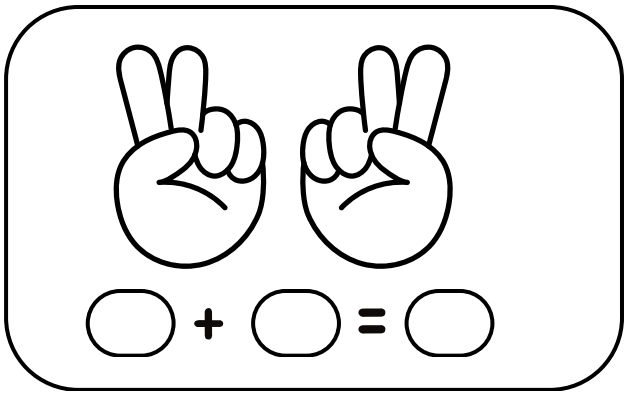

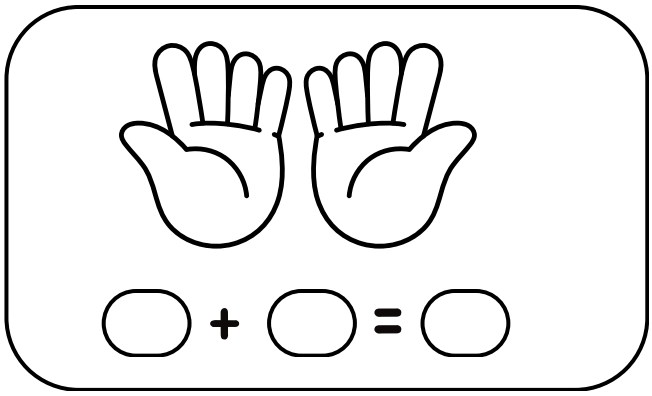

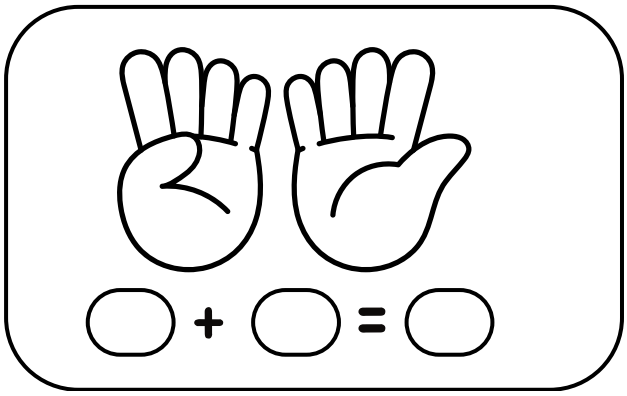

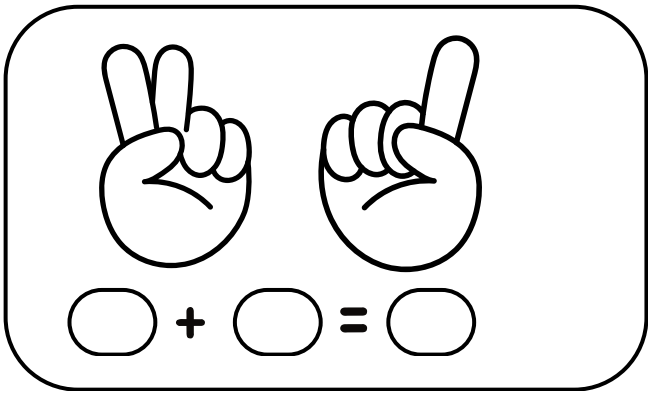

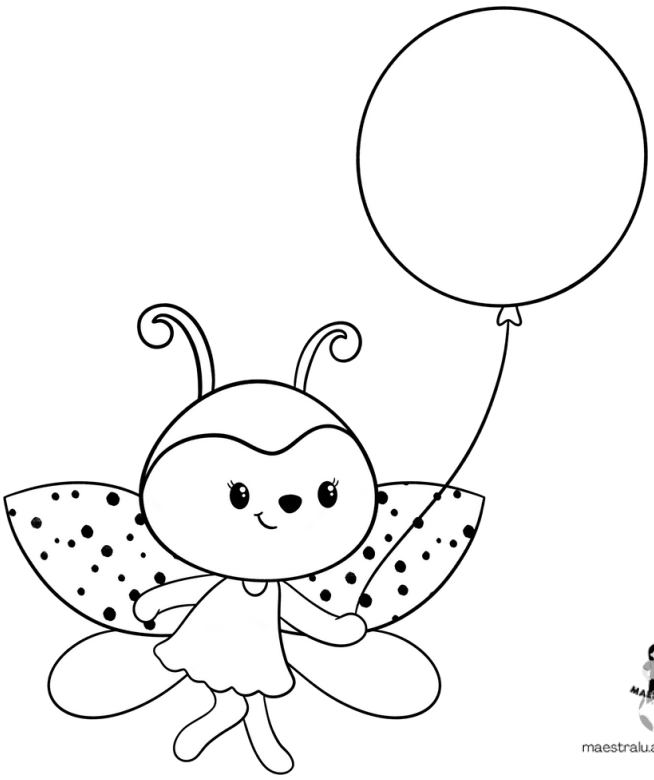

maestralu.altervista.org

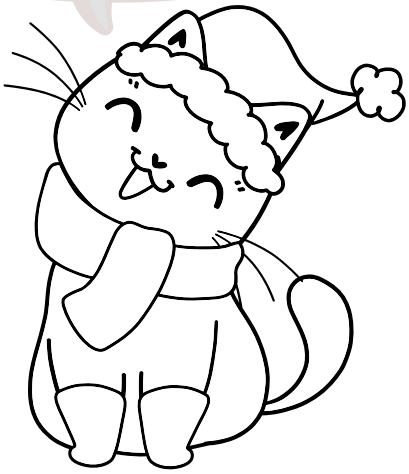

ESEGUI LE ADDIZIONI IN TABELLA

maestralu.altervista.org

+	3	1	4	0	2	5
1						
3						
5						
4						
2						
6						

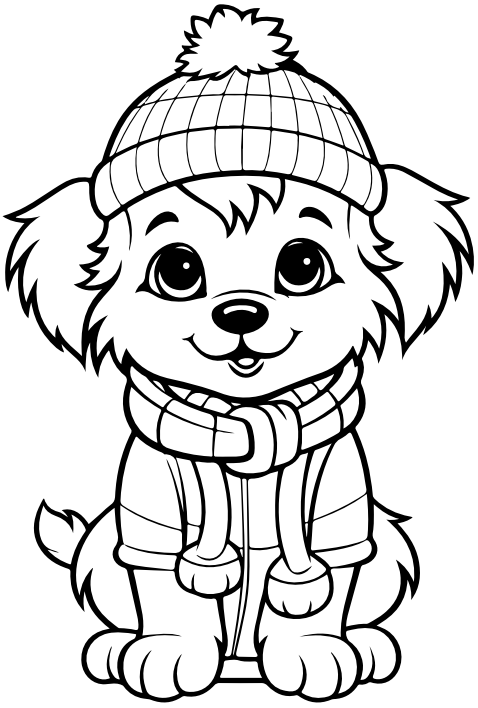

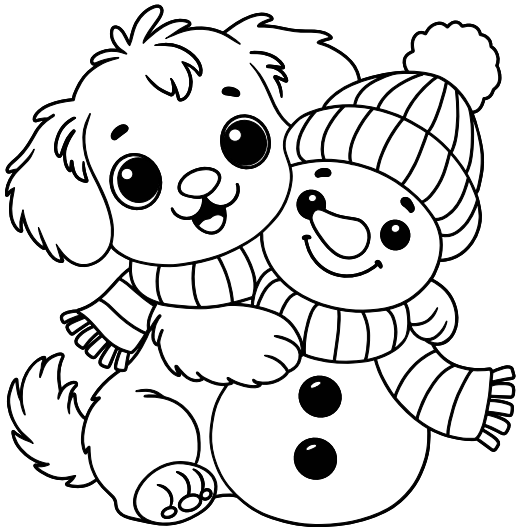

+	5	6	7	8	9	10
0						
5						
3						
1						
4						
2						

+	5	6	7	8	9	10
5						
6						
7						
8						
9						
10						

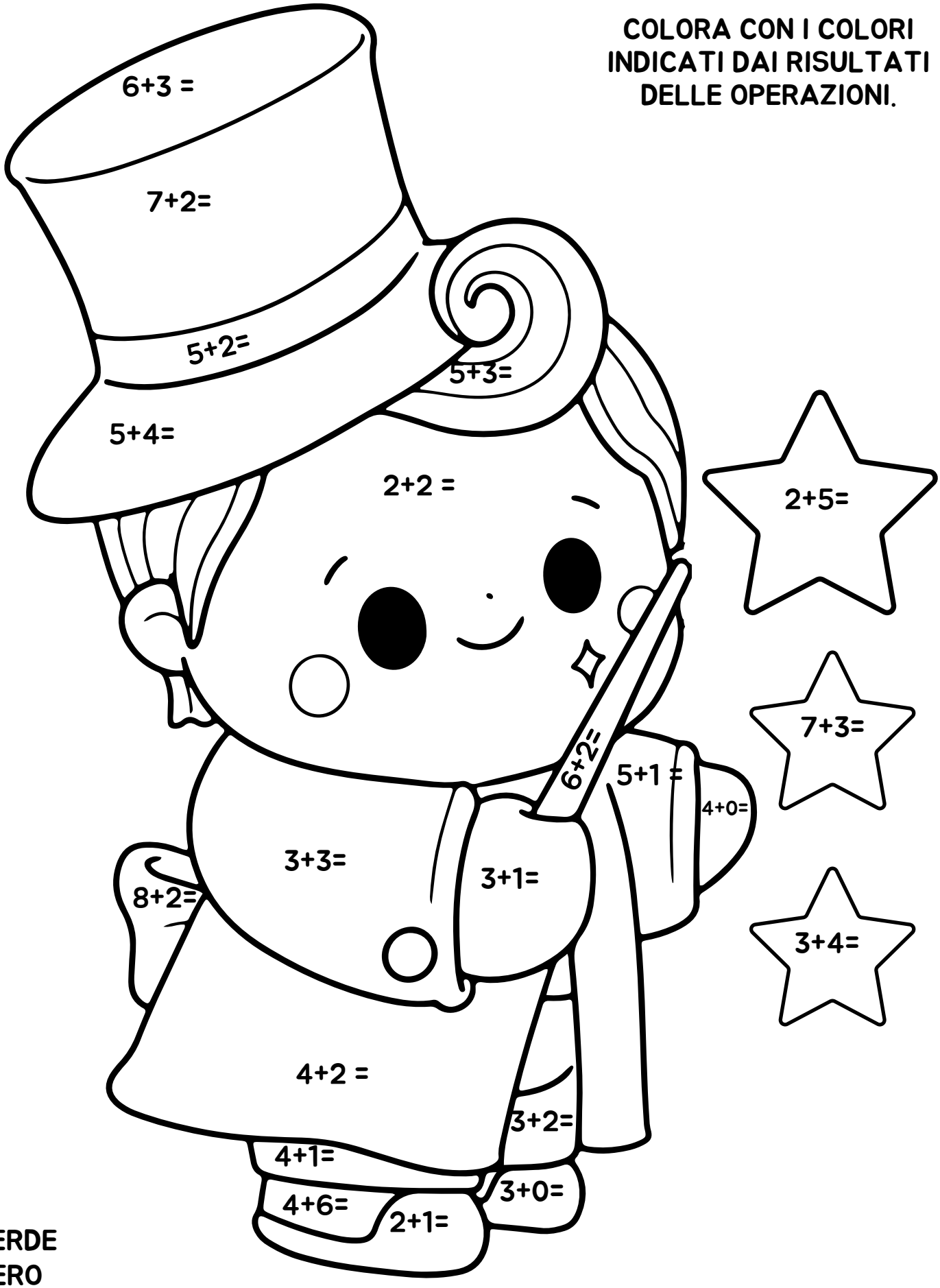

COLORA CON I COLORI INDICATI DAI RISULTATI DELLE OPERAZIONI.

10 = VERDE
9 = NERO
8 = MARRONE
7 = GIALLO
6 = ROSSO
5 = AZZURRO
4 = ROSA
3 = GRIGIO

maestralu.altervista.org

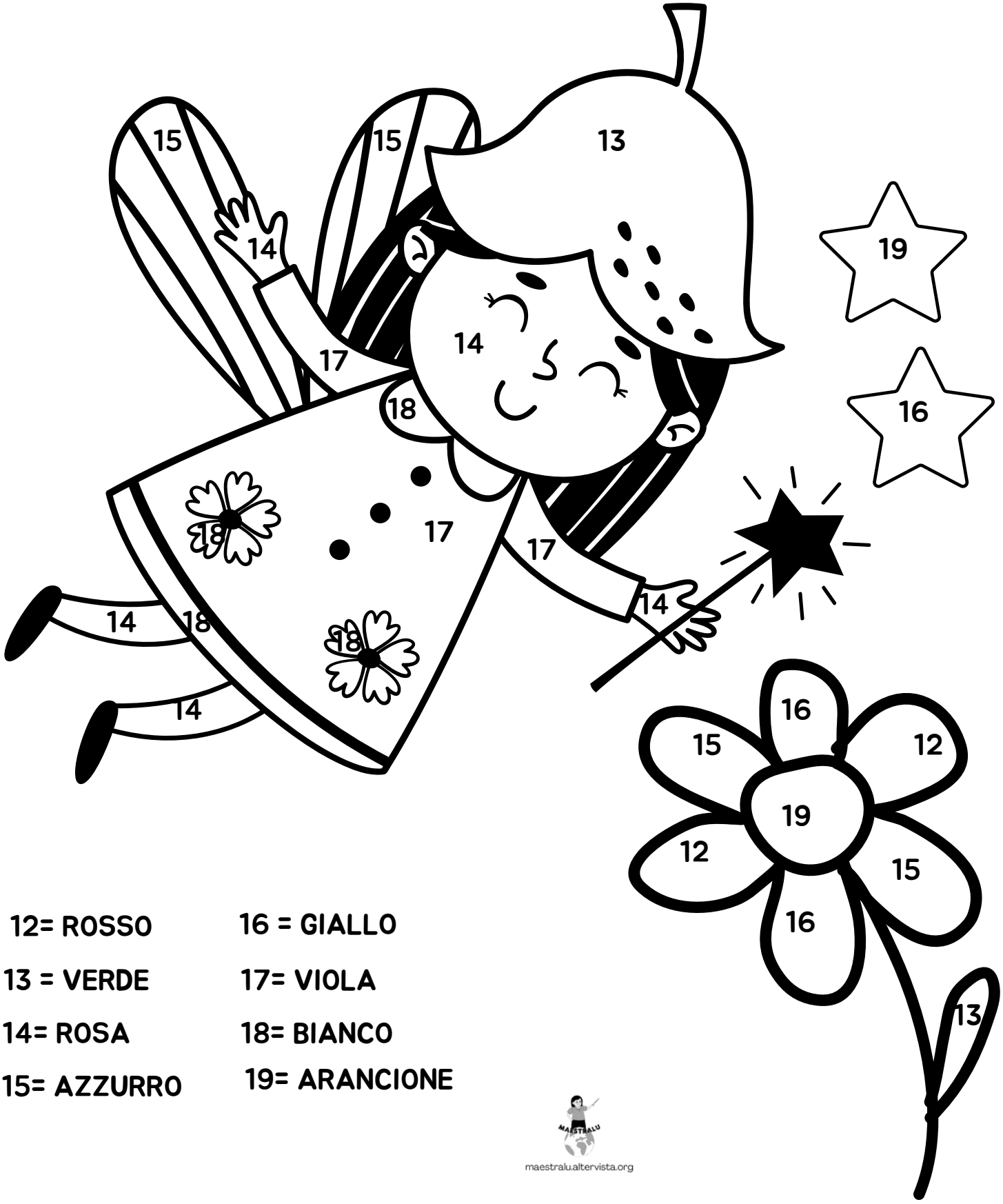

ESEGUI I CALCOLI E POI COLORA CON I COLORI INDICATI DAI RISULTATI DELLE OPERAZIONI.

10+2=	7+7=	11+4=	10+6=	10+7=
12+2=	10+5=	9+9=	10+4=	9+8=
9+8=	12+6=	10+9=	11+5=	9+5=
11+7=	13+4=	8+7=	9+4=	6+9=
7+6=	4+8=	14+5=	13+5=	8+6=

12= ROSSO

13 = VERDE

14= ROSA

15= AZZURRO

16 = GIALLO

17= VIOLA

18= BIANCO

19= ARANCIONE

maestralu.altervista.org