maestralu.altervista.org

Rappresenta i numeri sull'abaco.

15

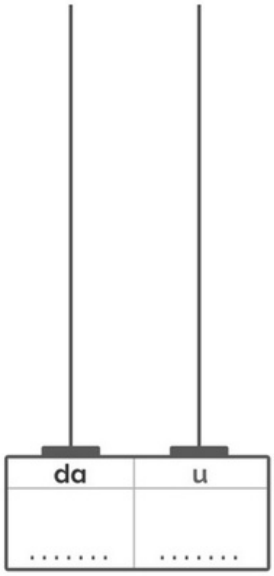

18

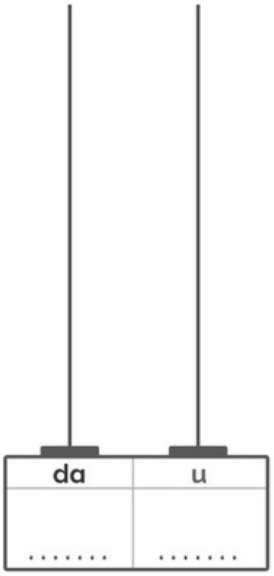

20

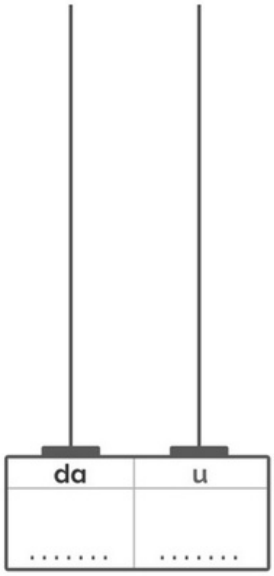

16

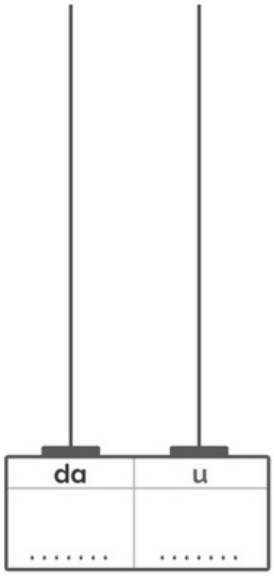

19

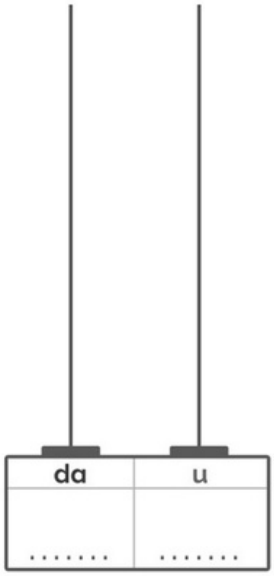

13

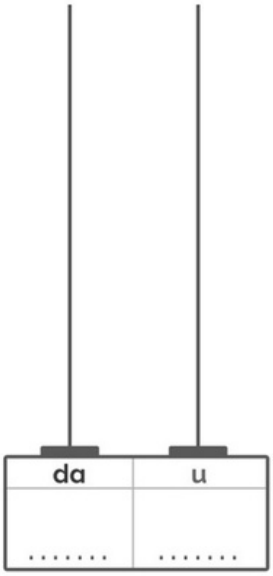

11

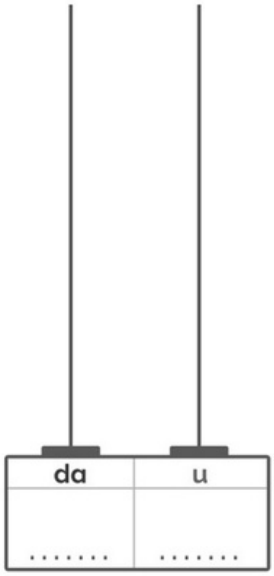

14

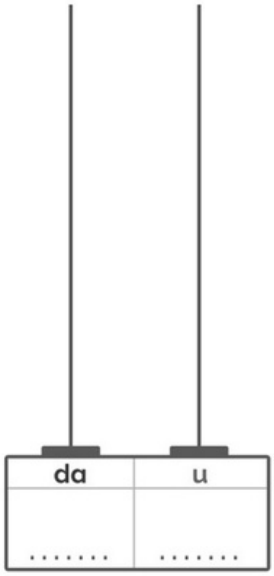

Scrivi i numeri dell'esercizio precedente in ordine progressivo.

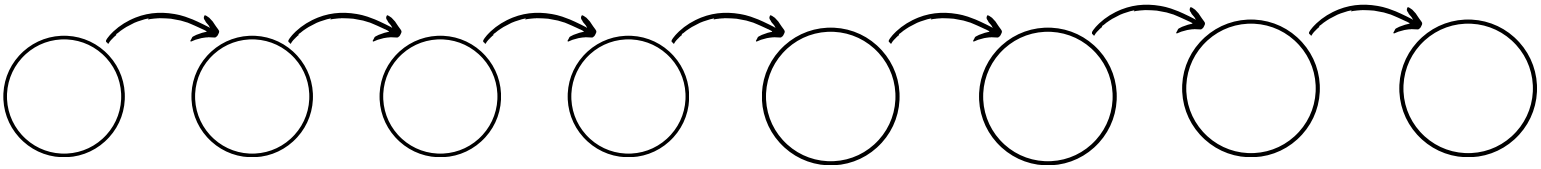

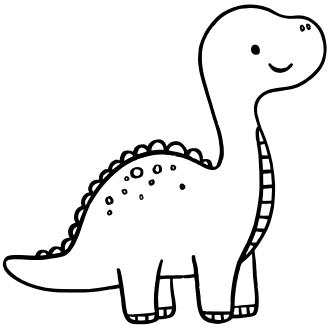

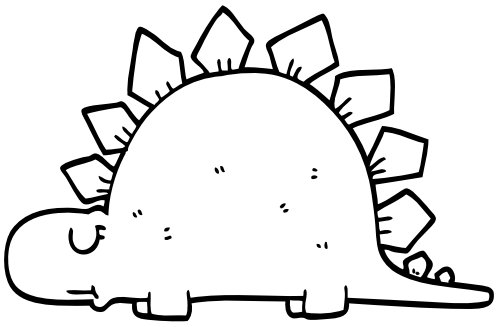

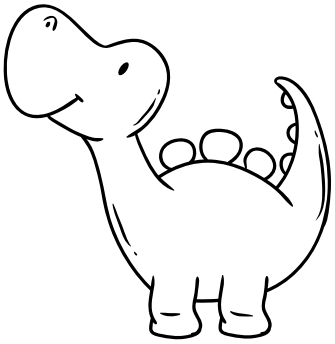