Osserva i disegni e scrivi la moltiplicazione

maestralu.altervista.org

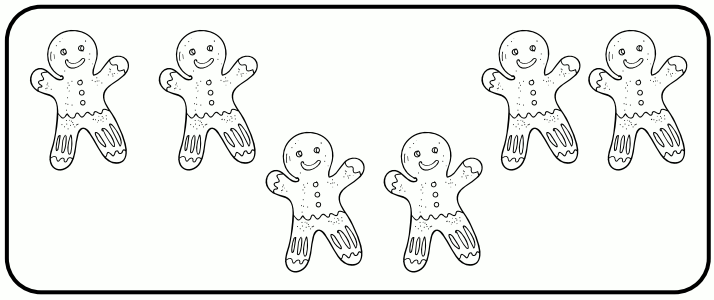

2 x ◯ = 6

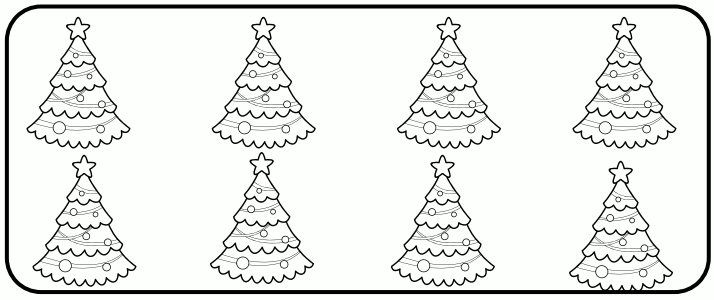

2 x ◯ = 8

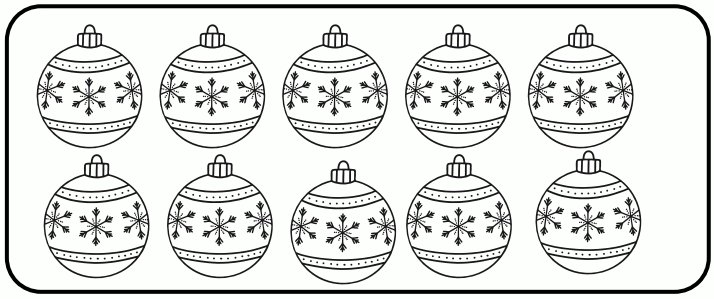

2 x ◯ = 10

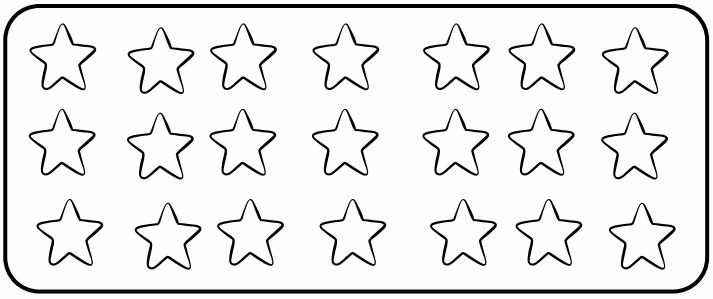

3 x ◯ = 21

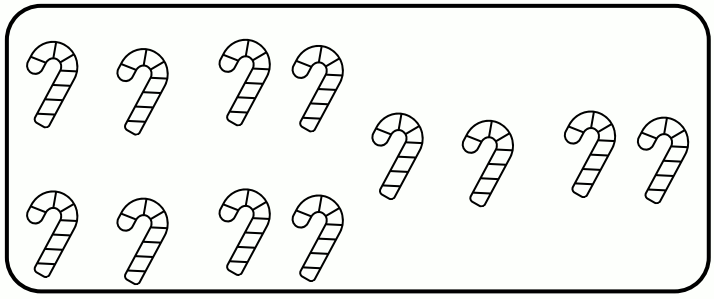

3 x ◯ = 12

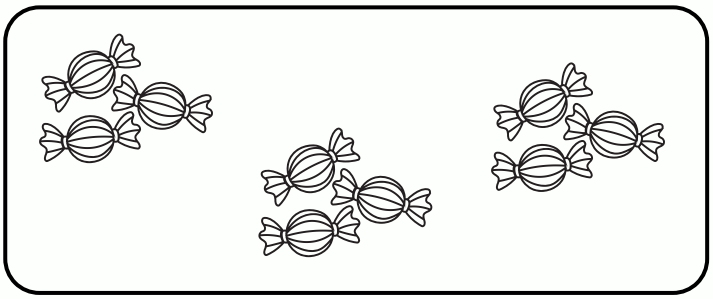

3 x ◯ = 9