① Conta quanti animali ci sono in ogni gruppo e scrivi il numero nella tabella

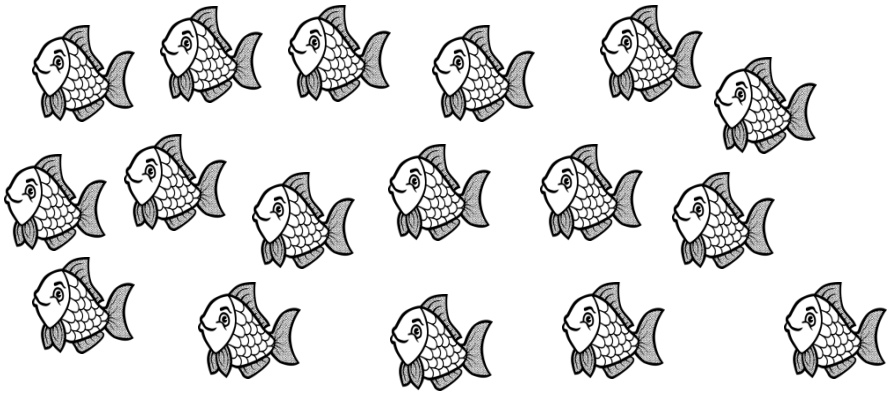

da	u

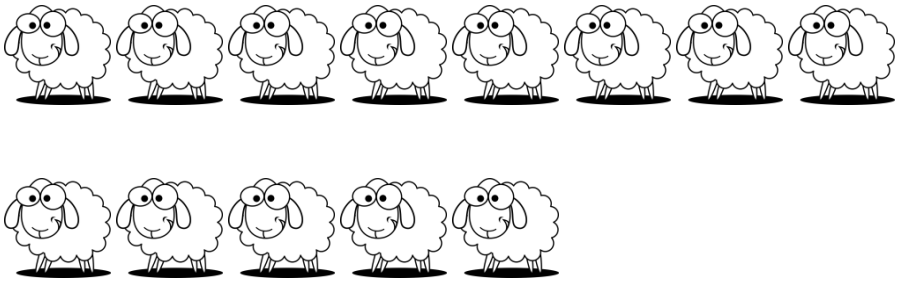

da	u

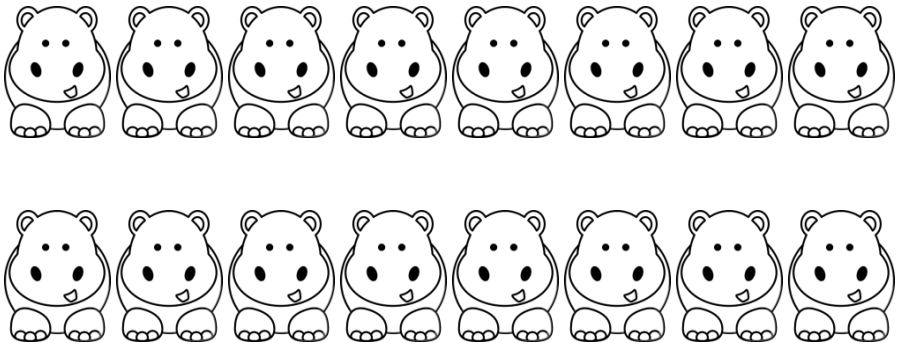

da	u

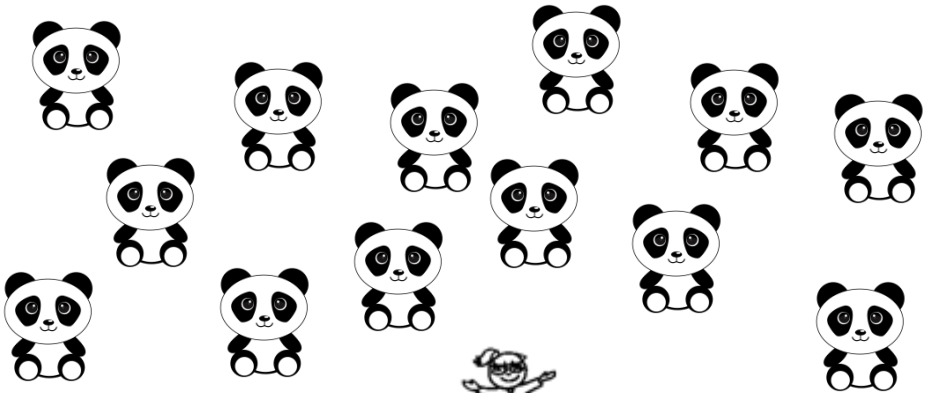

da	u

maestralu.altervista.org