① Osserva la parte colorata e scrivi la frazione corrispondente

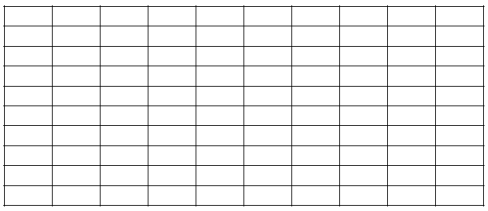

$\frac{20}{100}$

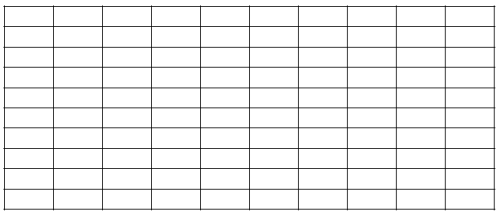

$\frac{36}{10}$

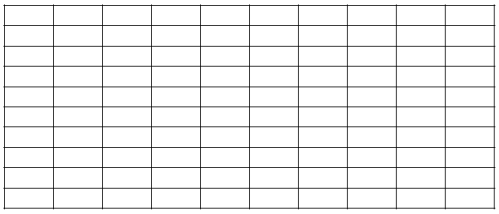

$\frac{75}{100}$

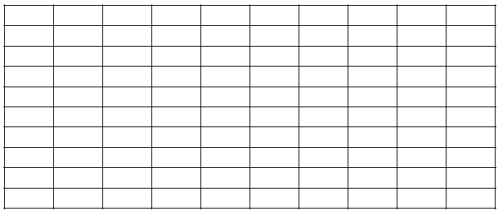

$\frac{42}{100}$

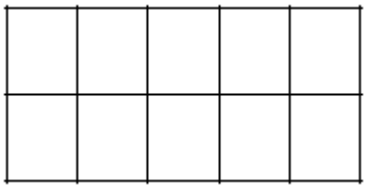

$\frac{4}{10}$

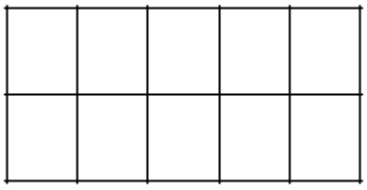

$\frac{8}{10}$

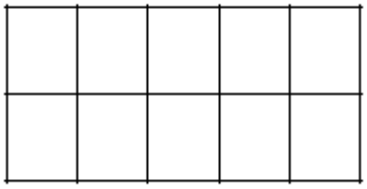

$\frac{2}{10}$

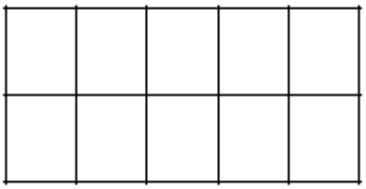

$\frac{1}{10}$

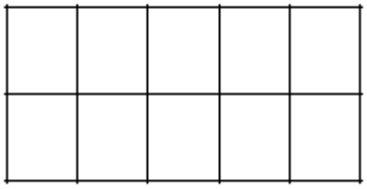

$\frac{6}{10}$

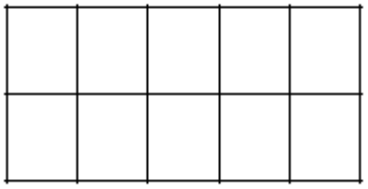

$\frac{10}{10}$

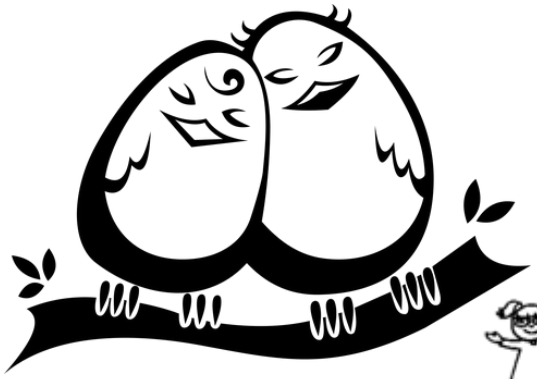

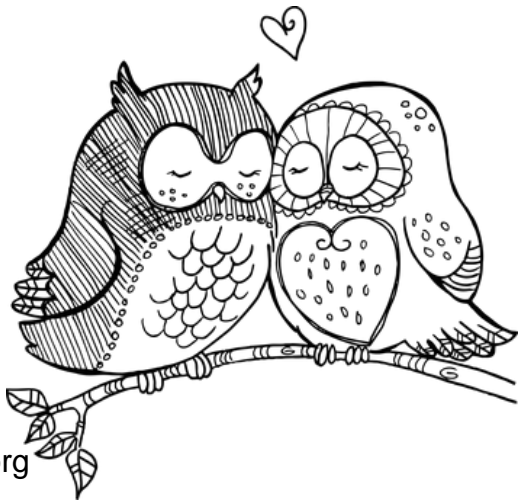